Finding Quarters

1.

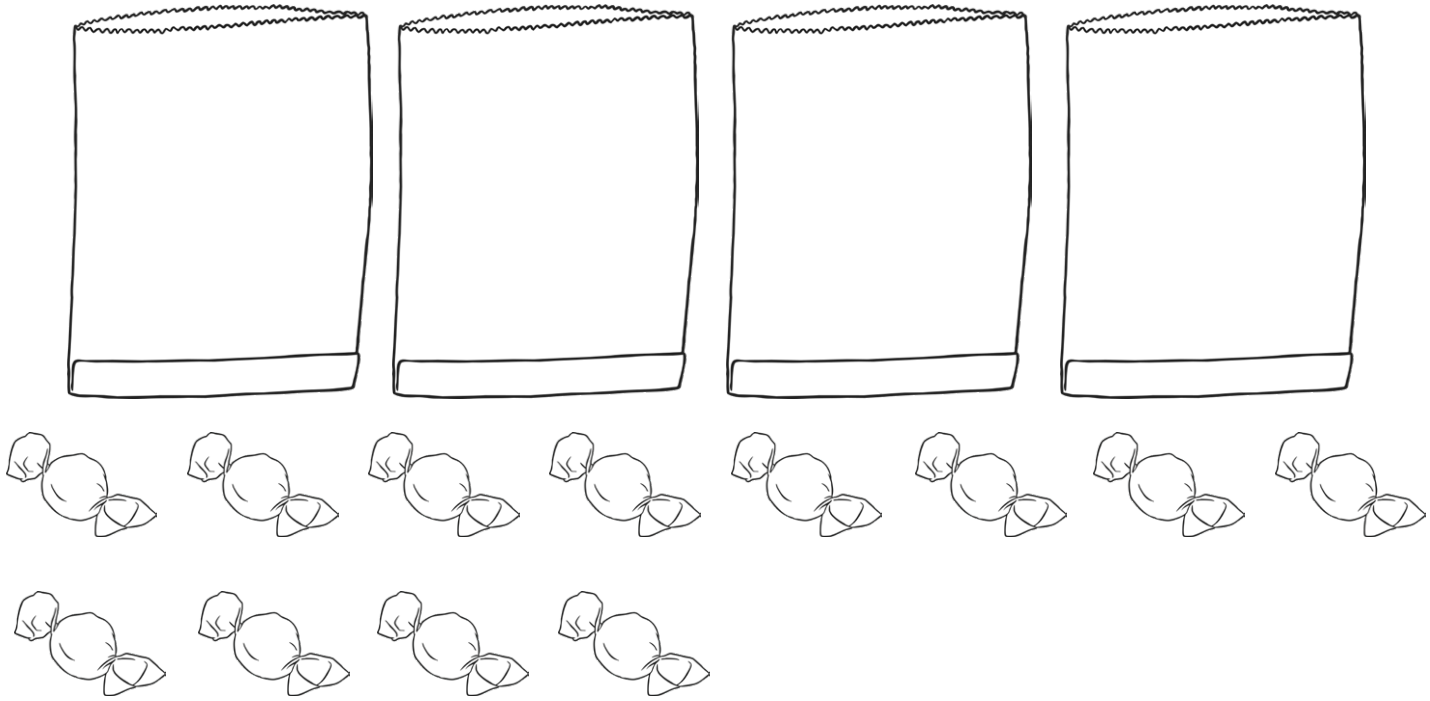

There are 12 lollies. Put $\frac{1}{4}$ of the lollies into each bag.

2.

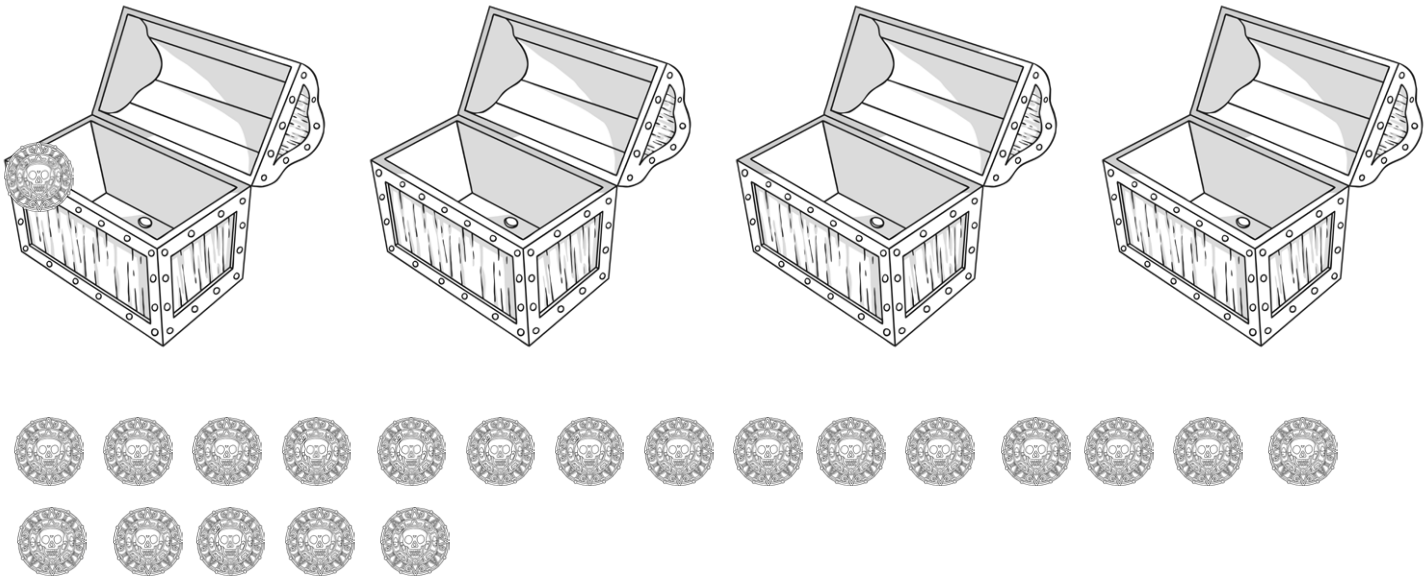

There are 20 coins. Put $\frac{1}{4}$ of the coins into each chest.

Finding Quarters

3.

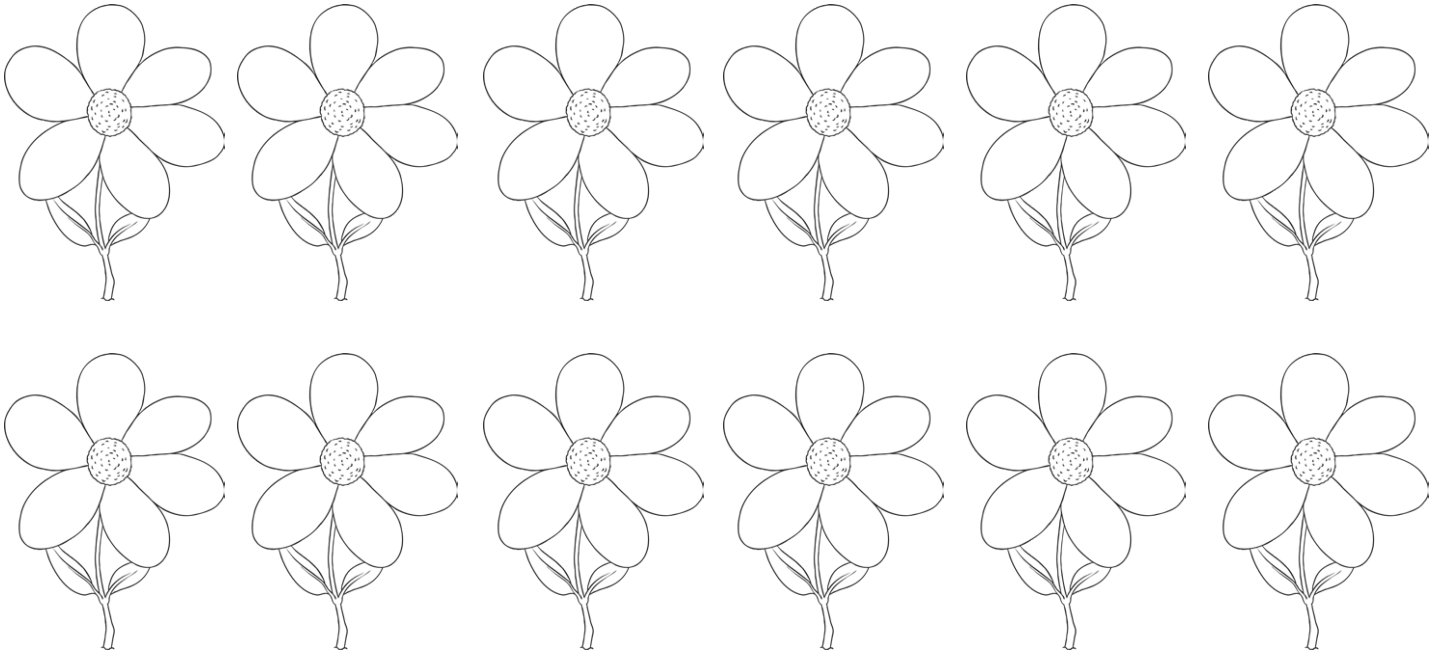

Colour $\frac{1}{4}$ of the flowers.

4. There are 28 children in the class. $\frac{1}{4}$ of them are girls. Draw the girls.