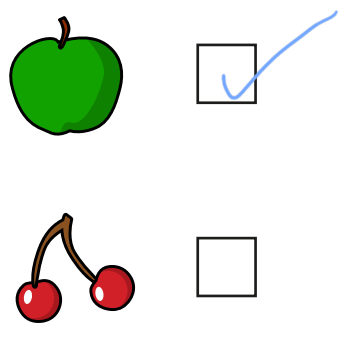



Introduce weight and mass

1 Which object is heavier?

Tick your answer.

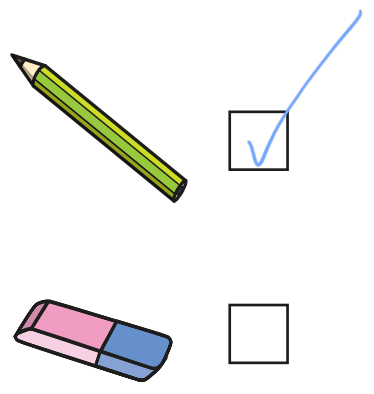



How do you know?



2 Which object is lighter?

Tick your answer.




How do you know?



3 The ball is lighter than the bottle.

Tick the picture that shows this.



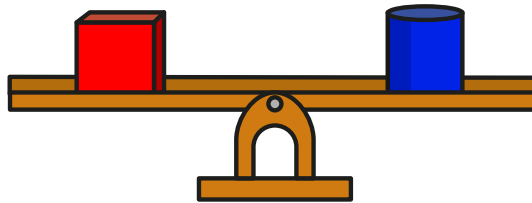
4 Choose a phrase to complete the sentences.

more than

less than


the same as

a)



The cube weighs the same as
the cylinder.

b)



The cuboid weighs more than
the sphere.