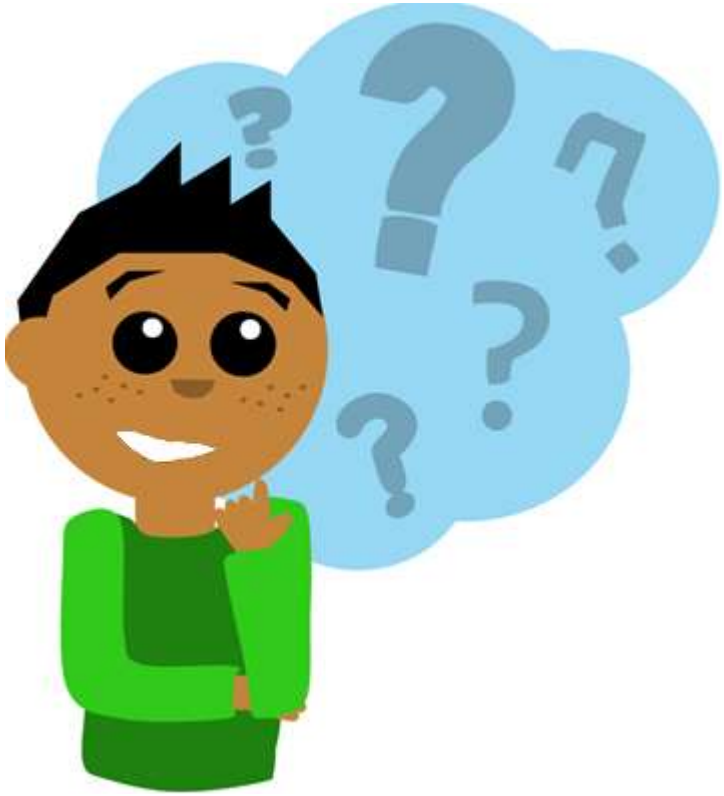

Year 1

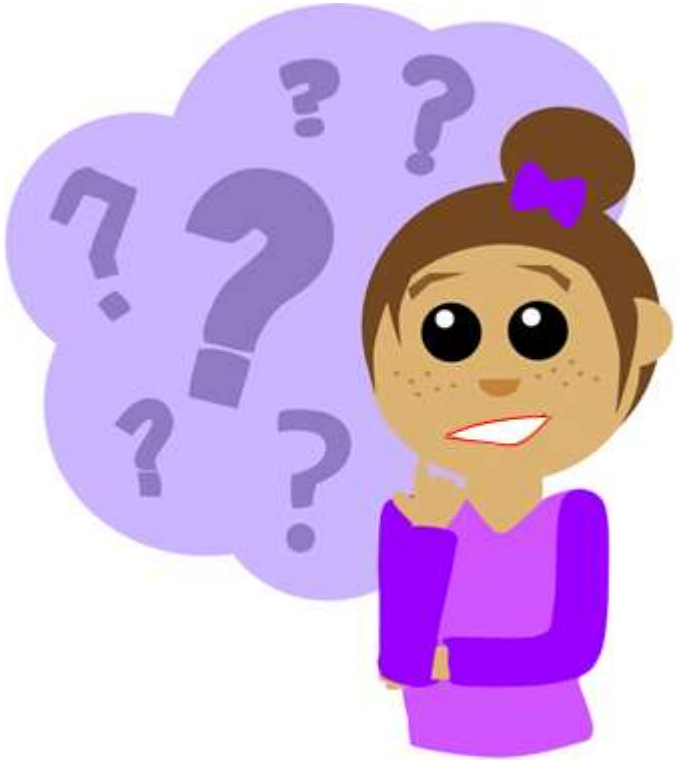

Question 1

Write 2 numbers that total 5

$\square + \square = 5$

Question 2

What is 10 take away 6?

Question 3

What is 3 less than 9

Question 4

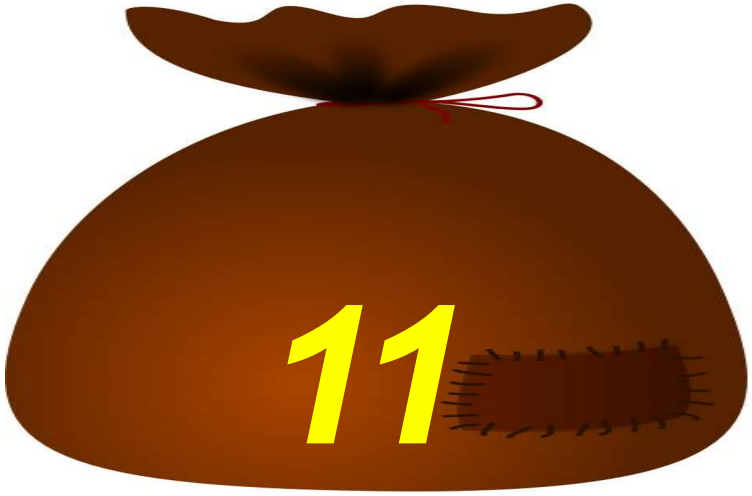

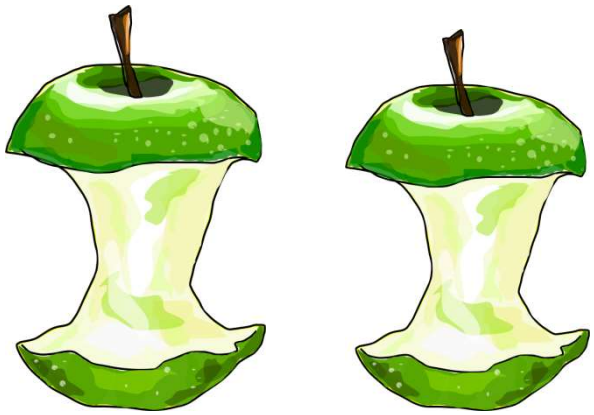

There were 11 apples in a bag. I ate 2 of them. How many were left?

Question 5

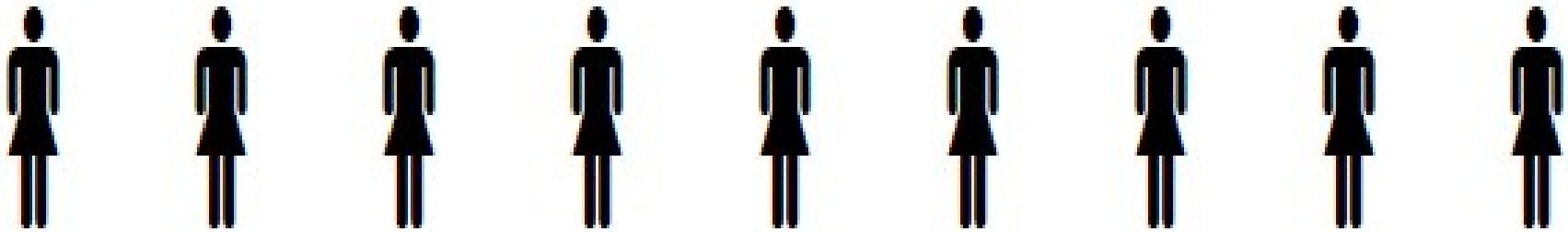

There are 9 children in the book corner. Five go and play in the home corner.

How many children are left in the book corner?

Question 6

What is the ***difference between*** 13 and 11?

Question 7

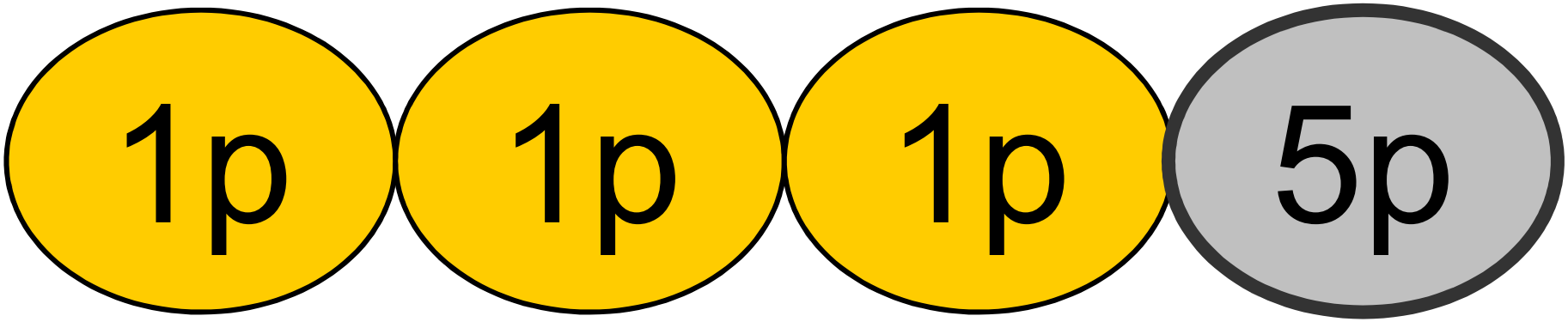

If I had a 5p piece and 3 1p pieces. How much will I have altogether?

Question 8

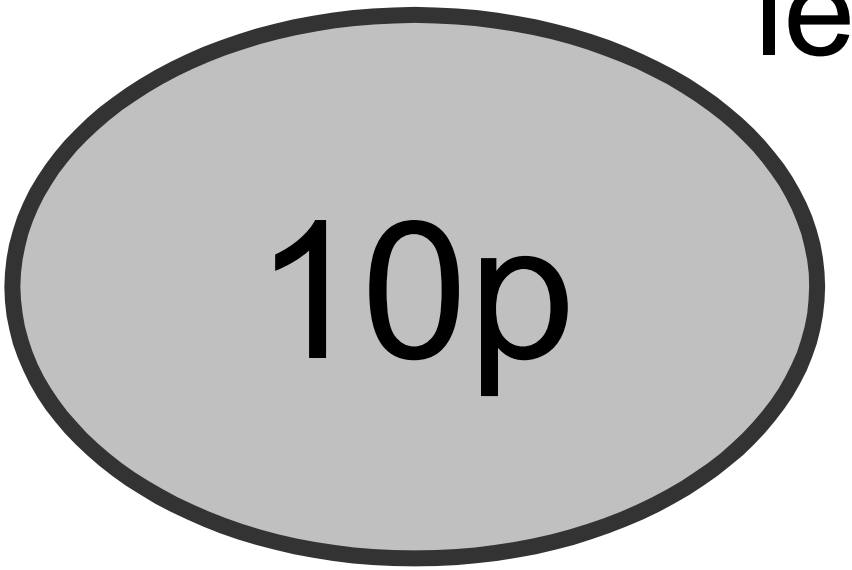

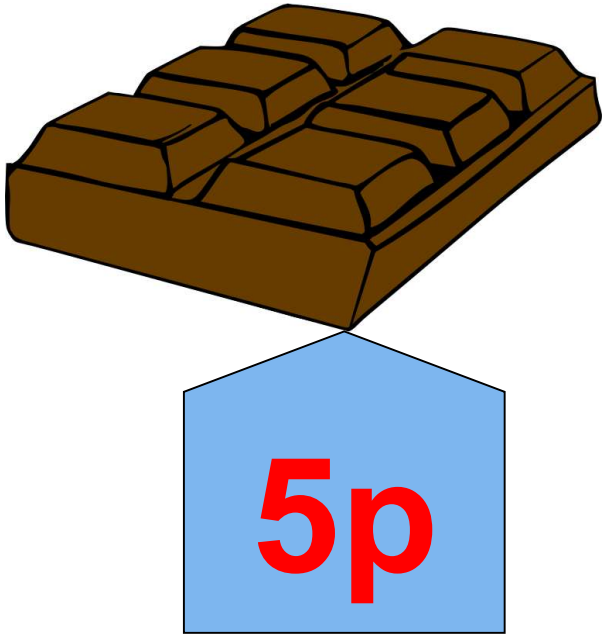

I went to the shop with 10p. I spent 5p. How much have I left?