Make equal groups – grouping

1

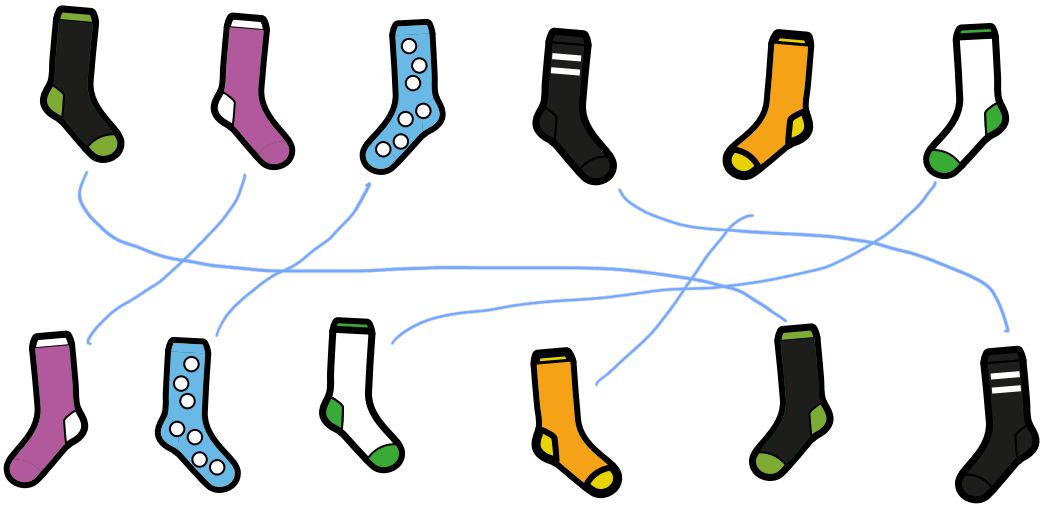

Here are some socks.

a) Draw lines to match the pairs of socks.

b) Complete the sentences.

There are 12 socks altogether.

There are 2 socks in each pair.

There are 6 pairs of socks.

2

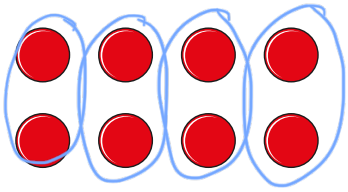

Here are some counters.

a) Circle groups of 2

b) Complete the sentences.

There are 8 counters altogether.

There are 4 equal groups of 2 counters.

3 Complete the sentences.

a)

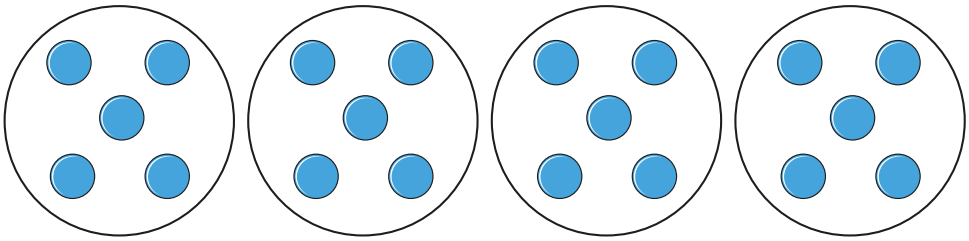

There are 20 counters altogether.

There are 4 equal groups of 5 counters.

b)

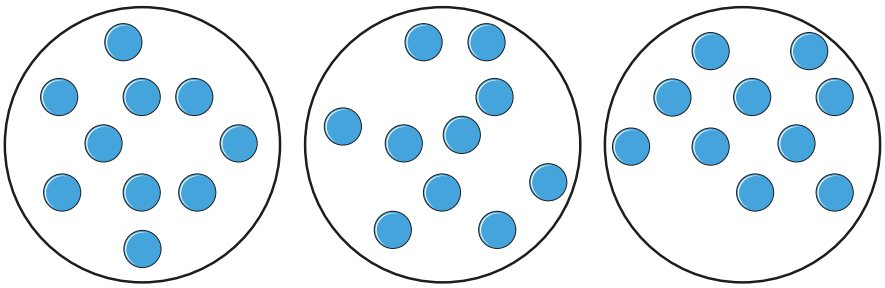

There are 30 counters altogether.

There are 3 equal groups of 10 counters.

4 Use 30 counters.

a) How many equal groups of 2 can you make? 15

b) How many equal groups of 5 can you make? 6

c) How many equal groups of 10 can you make? 3

Talk about your answers.

© White Rose Maths 2020