Fractions

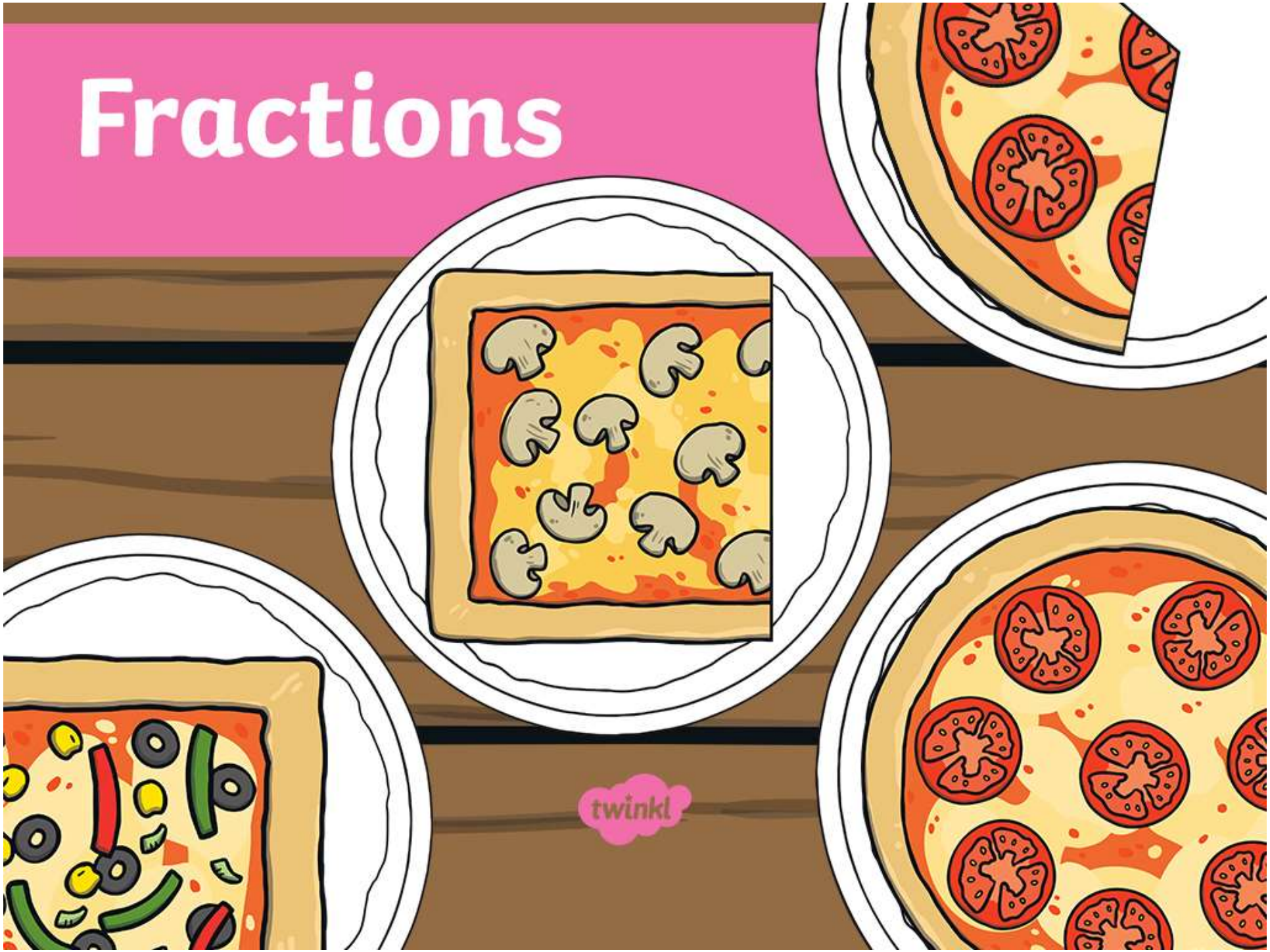

Is it a half?

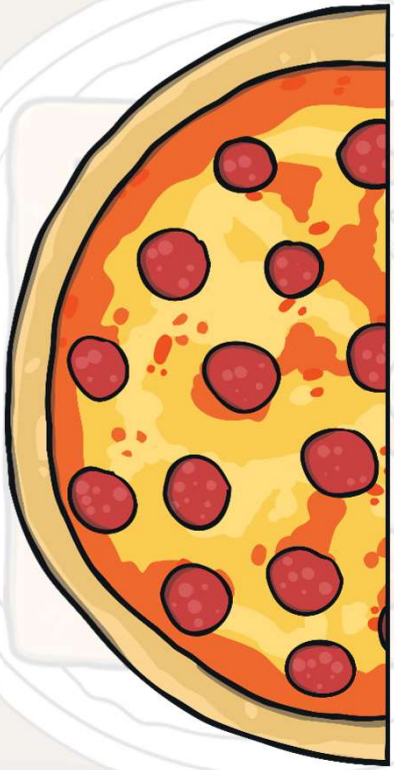

Answer on the next page.

Is it a half?

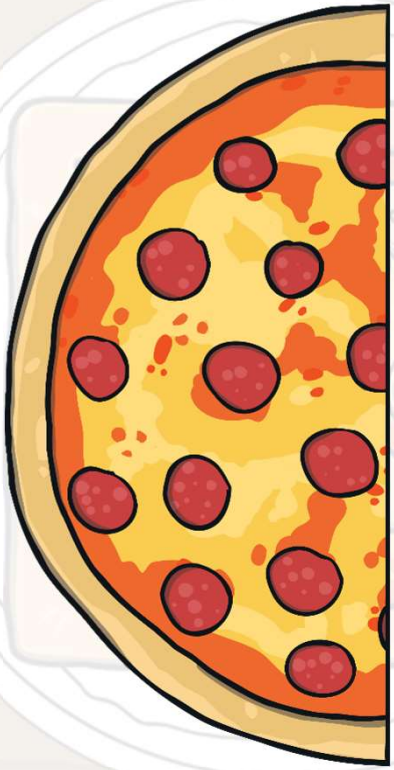

answer

Yes, it is a half because it is divided into two equal parts.

Is it a half?

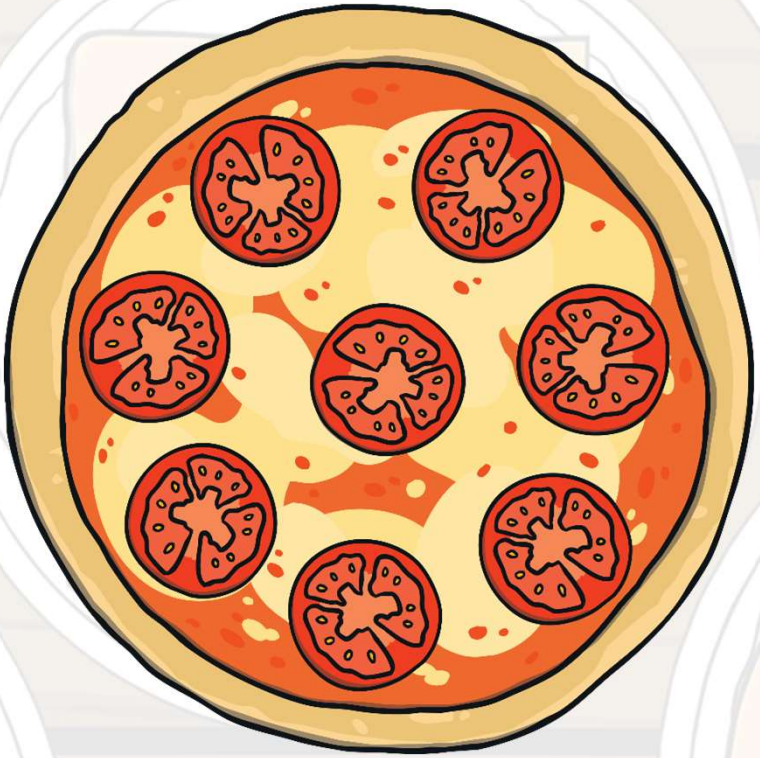

Answer on the next page.

Is it a half?

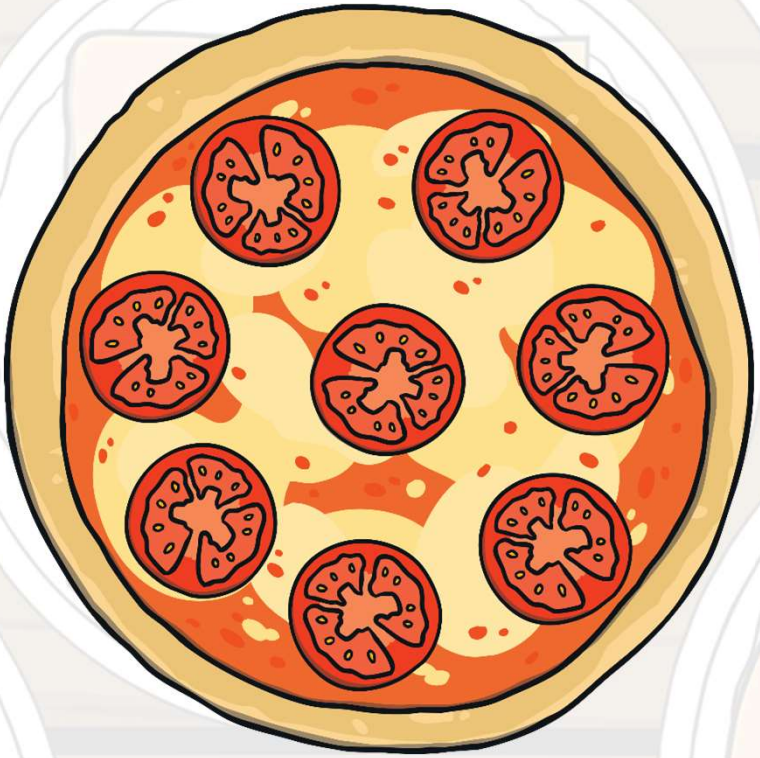

answer No, because it's a whole shape.

Is it a half?

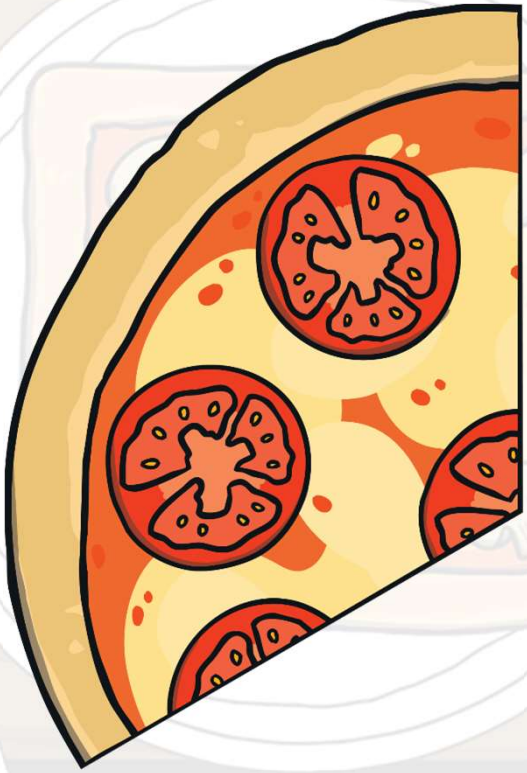

Answer on the next page.

Is it a half?

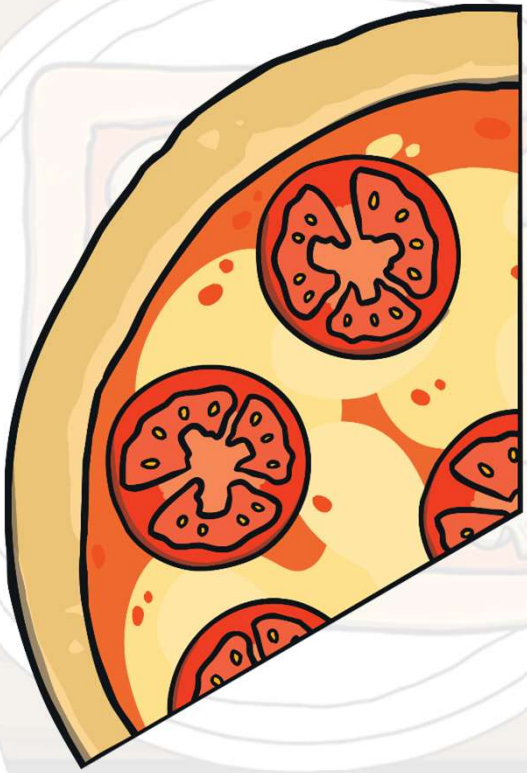

answer

No, because the parts are not equal.

Is it a half?

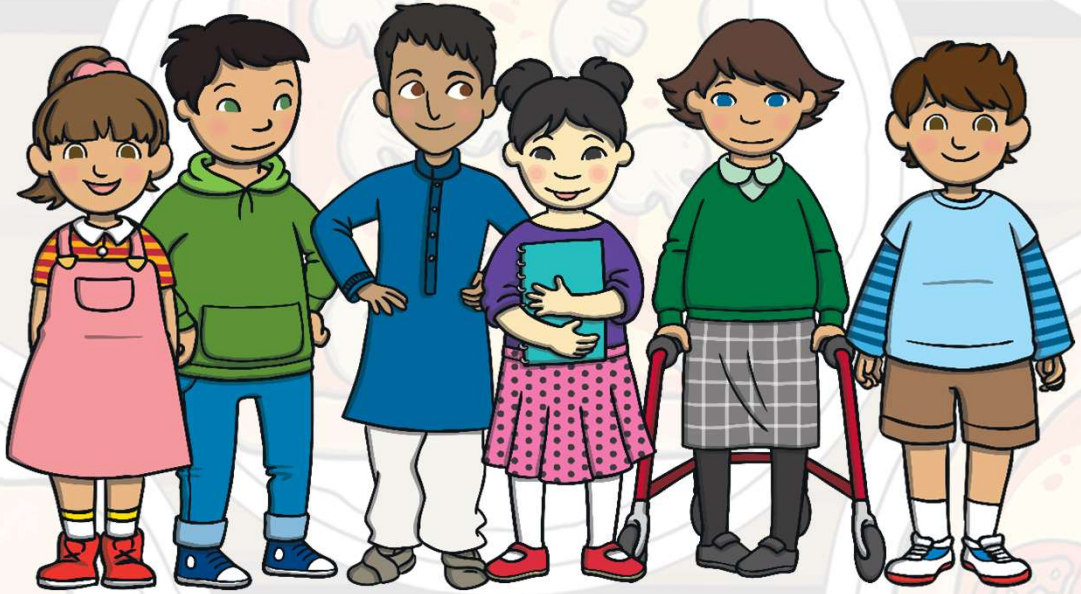

Half of the class are girls.
There are 6 girls.
How many children are in the class altogether?

Answer on the next page.

Is it a half?

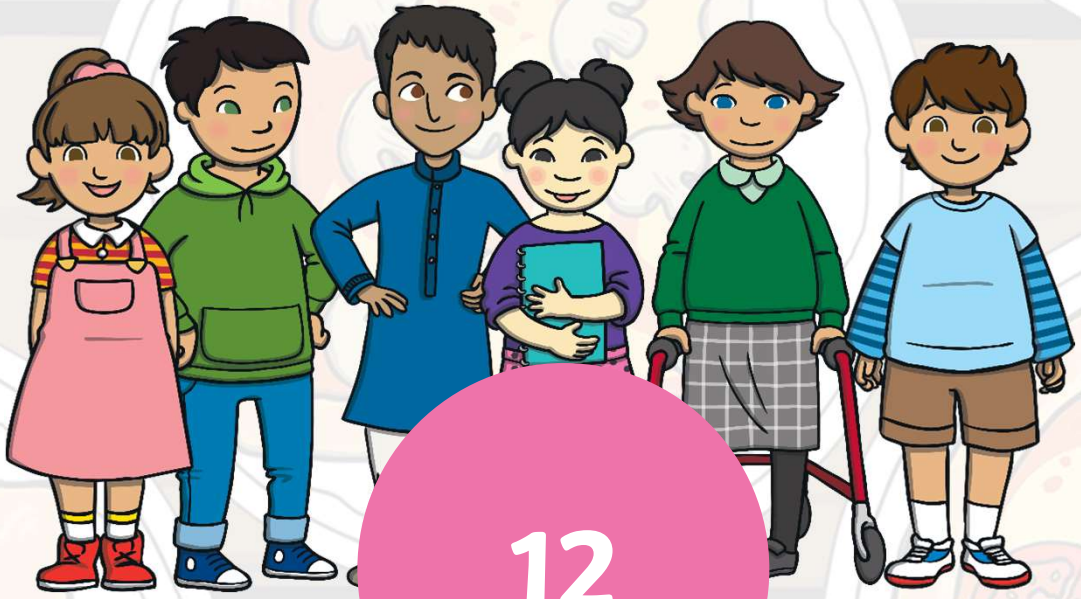

Half of the class are girls.
There are 6 girls.
How many children are in the class altogether?

12

answer

Halve It!

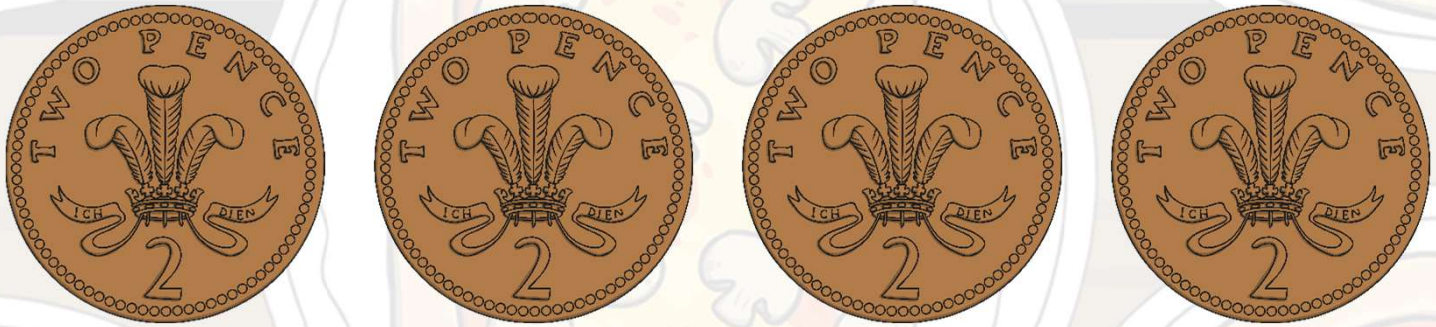

What is half of this amount?

Answer on the next page.

Halve It!

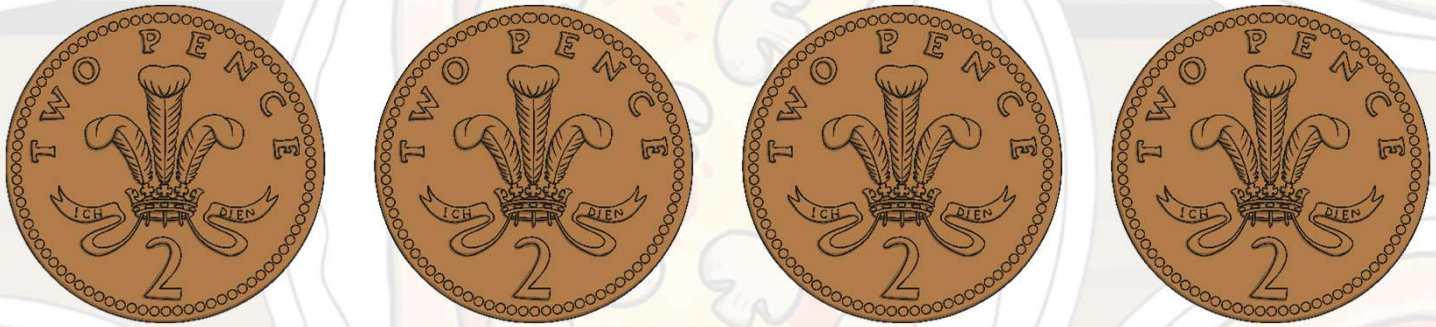

What is half of this amount?

4p

answer

Halve It!

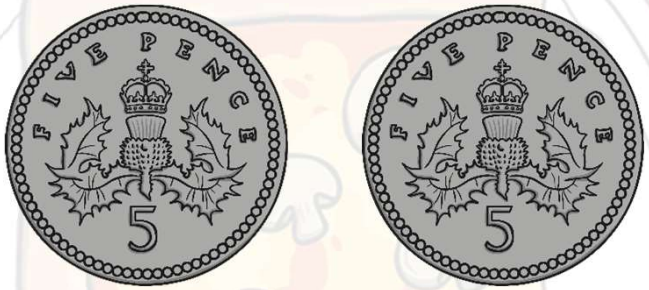

What is half of this amount?

Answer on the next page.

Halve It!

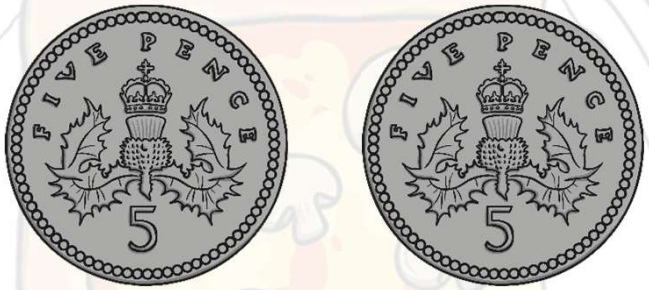

What is half of this amount?

5p

answer

Halve It!

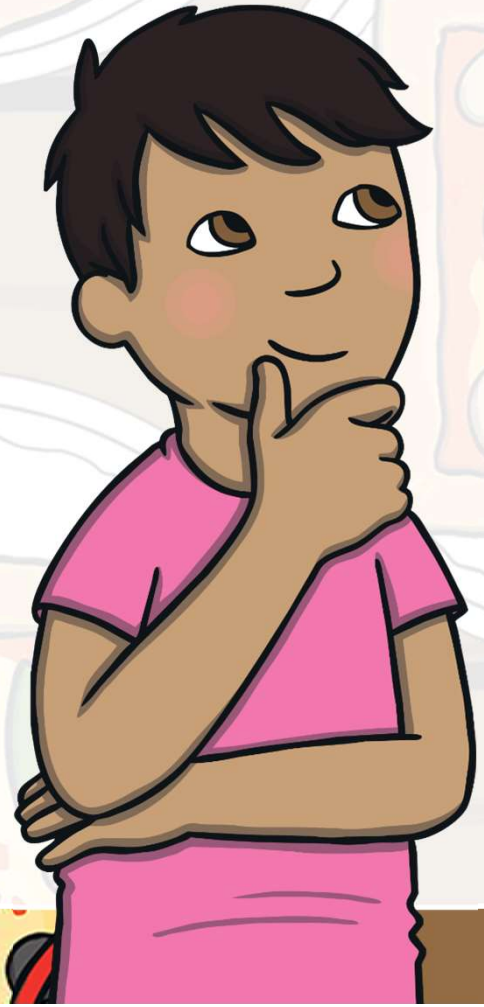

What number is half of 10?

Answer on the next page.

Halve It!

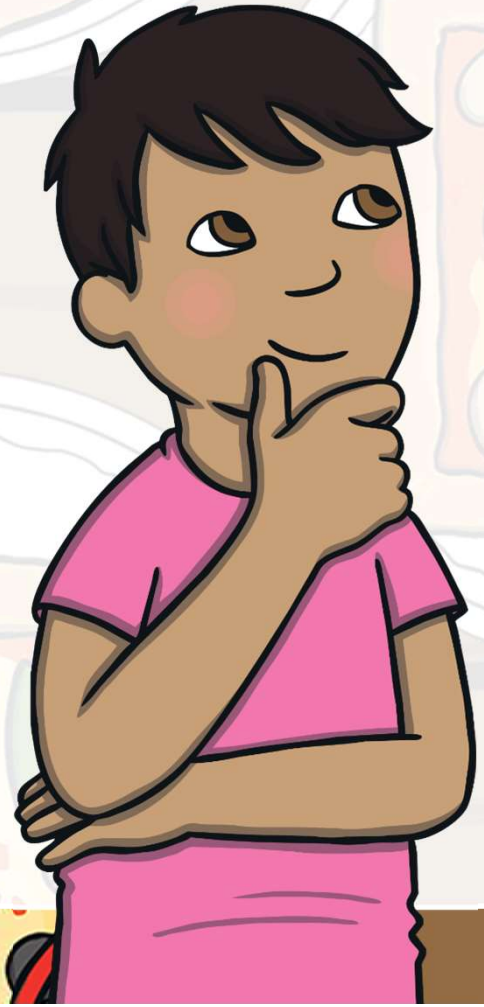

What number is half of 10?

5p

answer

Halve It!

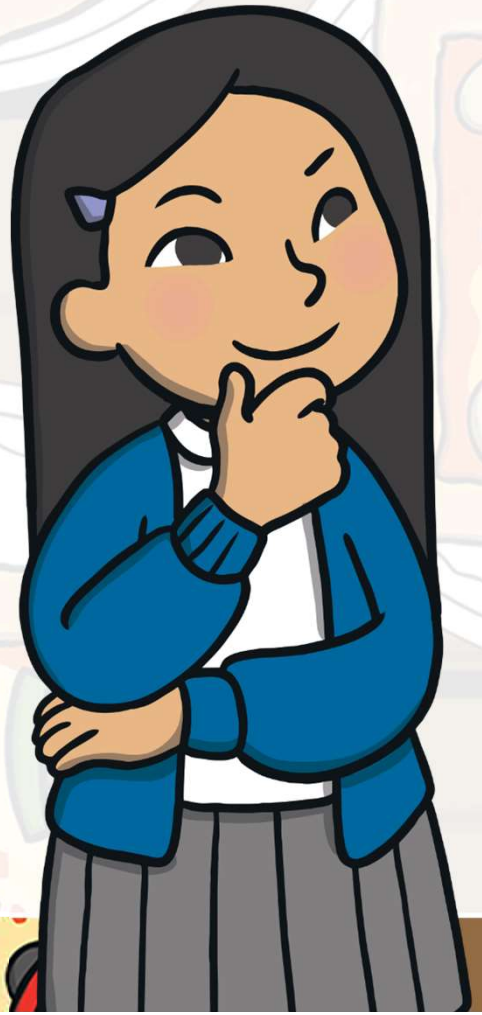

What number is half of 12?

Answer on the next page.

Halve It!

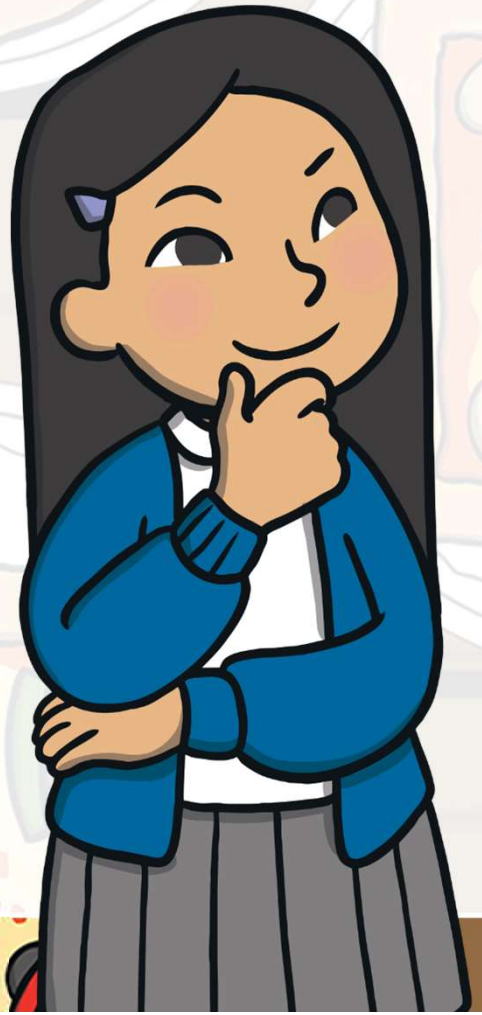

What number is half of 12?

6p

answer

Halve It!

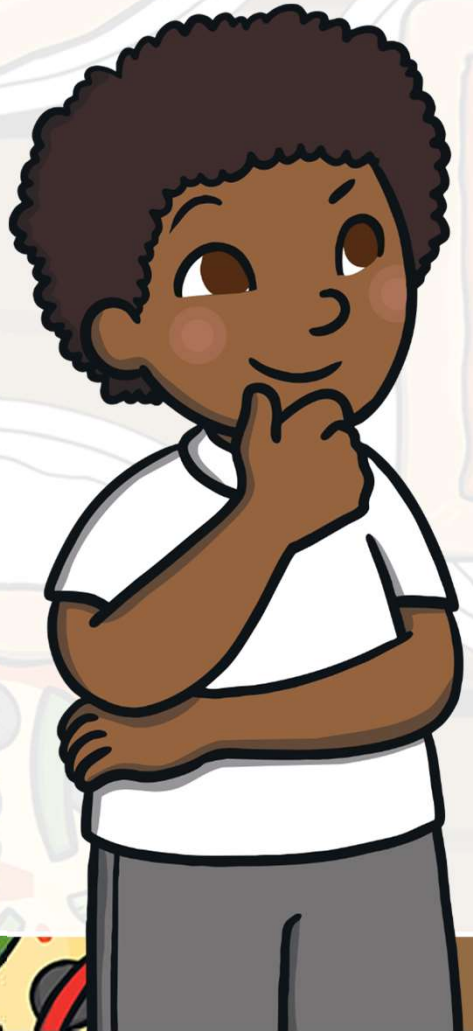

What number is half of 20?

Answer on the next page.

Halve It!

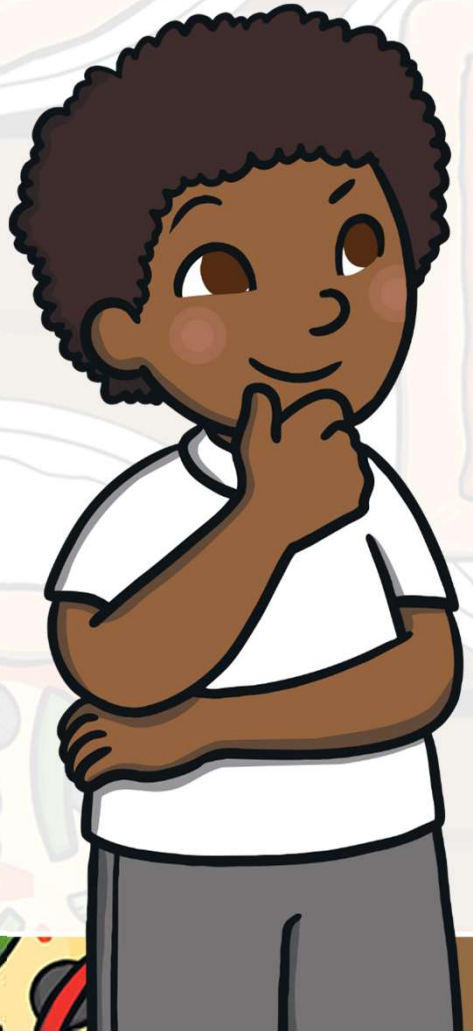

What number is half of 20?

10p

answer

Is it a quarter?

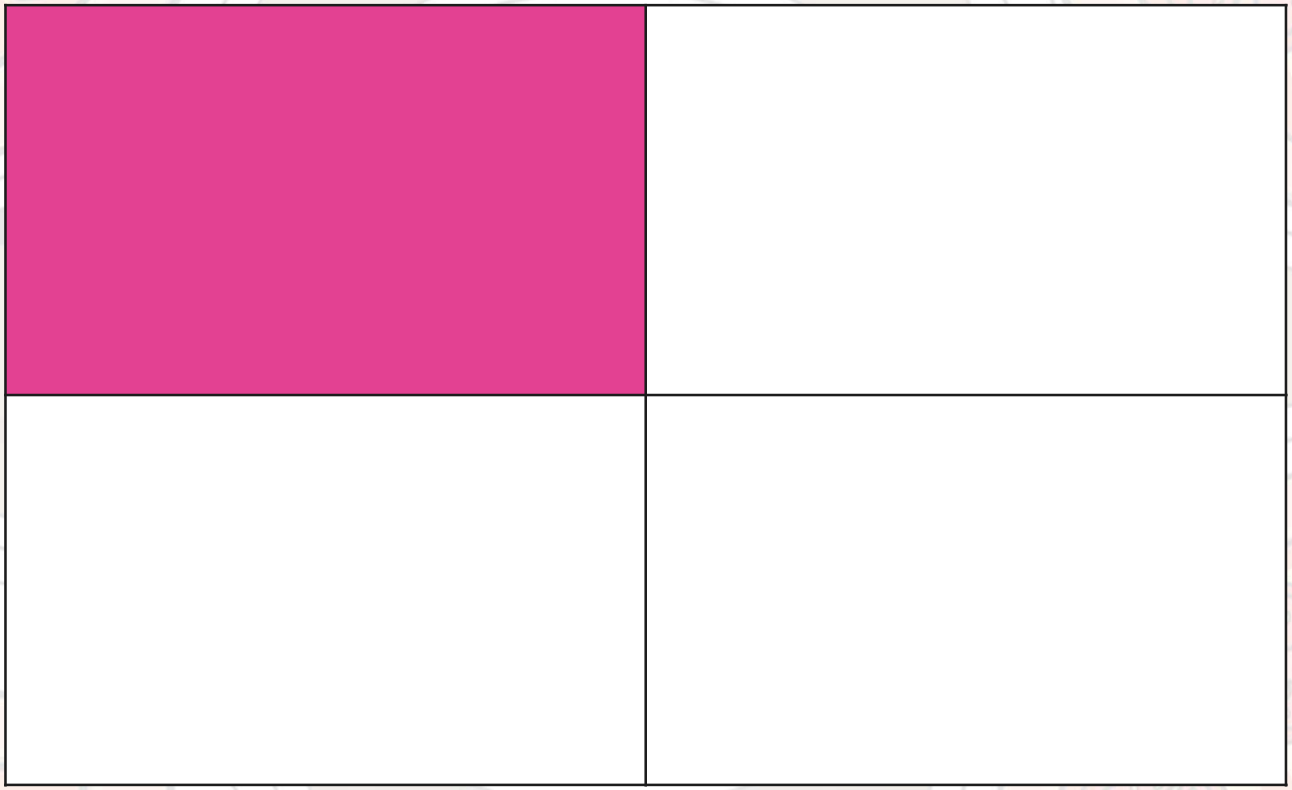

Answer on the next page.

Is it a quarter?

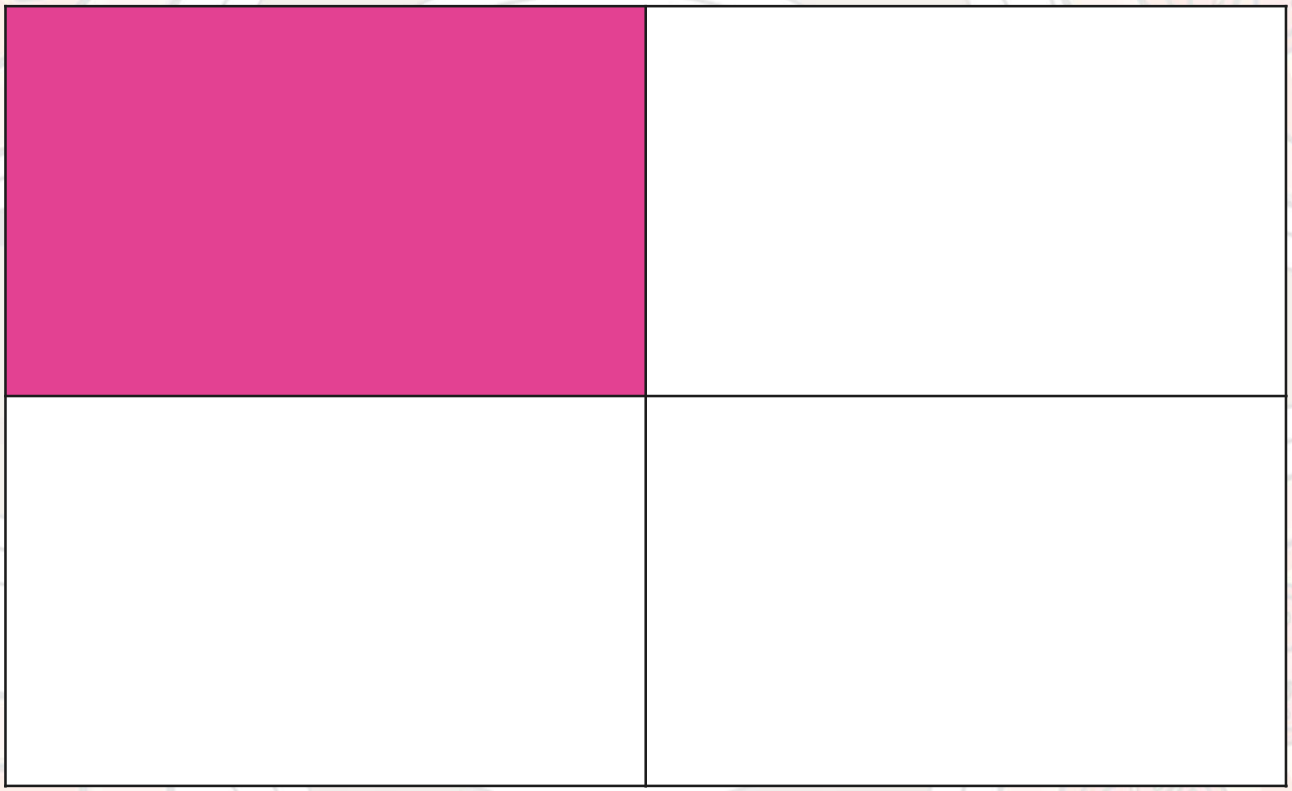

answer

Yes, because it is divided into four equal parts.

Is it a quarter?

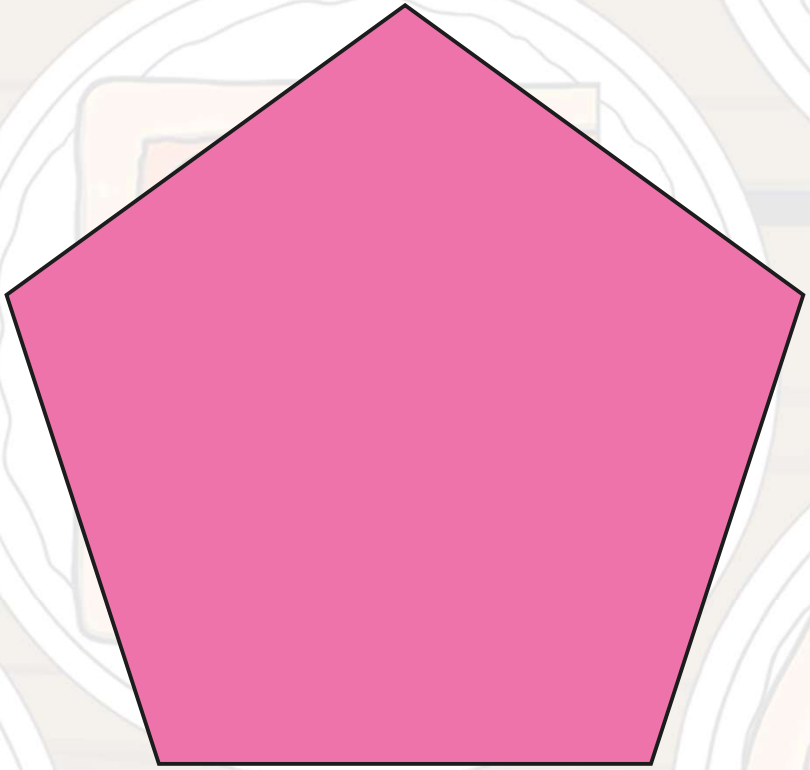

Answer on the next page.

Is it a quarter?

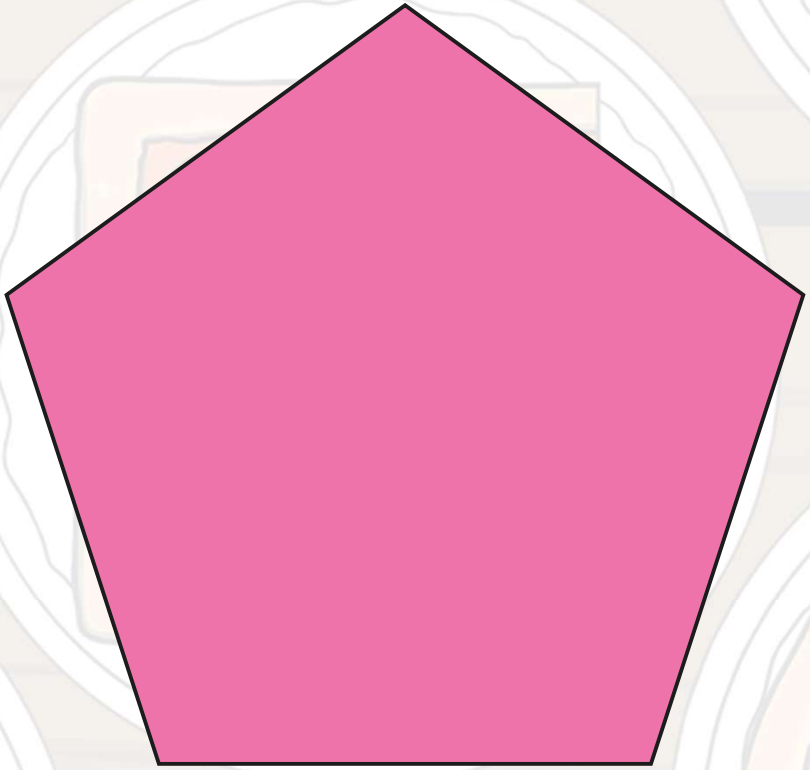

answer

No, because it is not divided into four equal parts.

Is it a quarter?

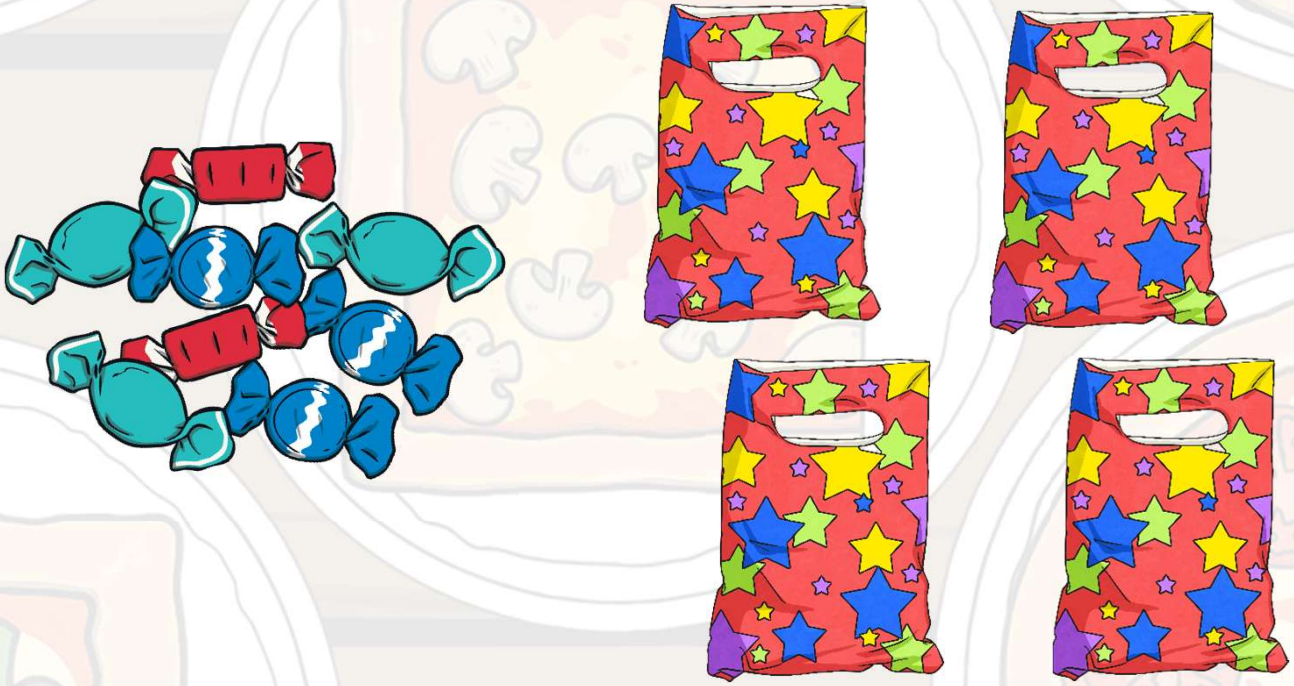

Ruby shared 8 sweets into 4 party bags.
How many sweets were in each party bag?

Answer on the next page.

Is it a quarter?

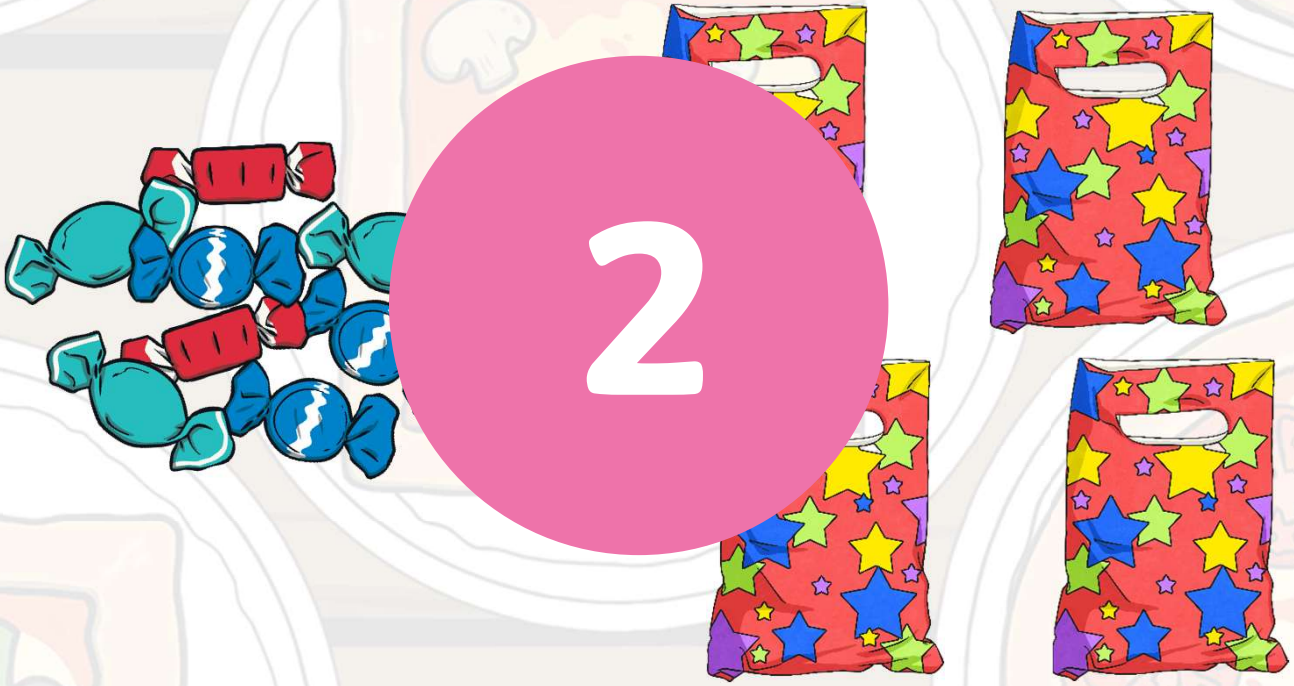

Ruby shared 8 sweets into 4 party bags.
How many sweets were in each party bag?

2

answer

Is it a quarter?

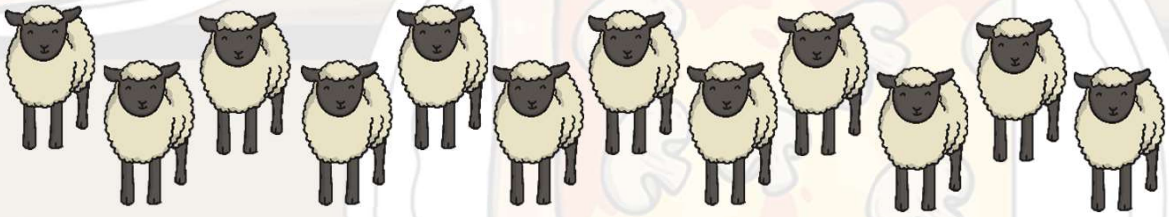

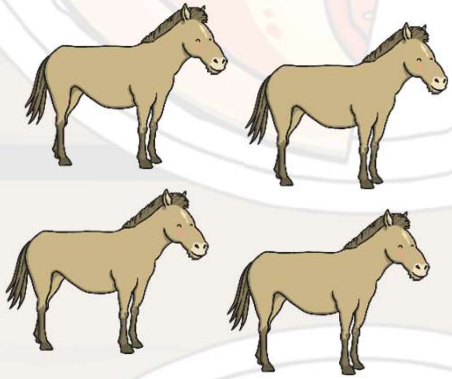

Share the animals equally into the pens.
How many animals are in each pen?

Answer on the next page.

Is it a quarter?

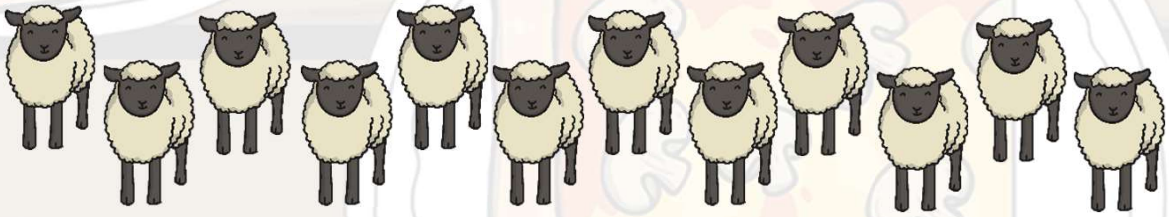

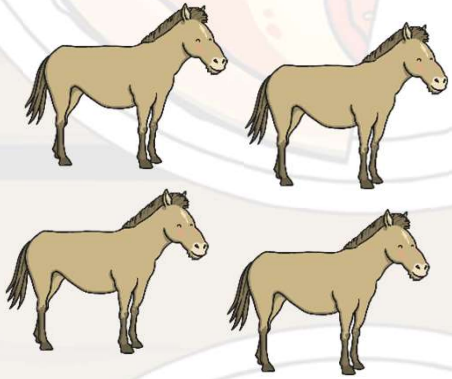

Share the animals equally into the pens.
How many animals are in each pen?

answer

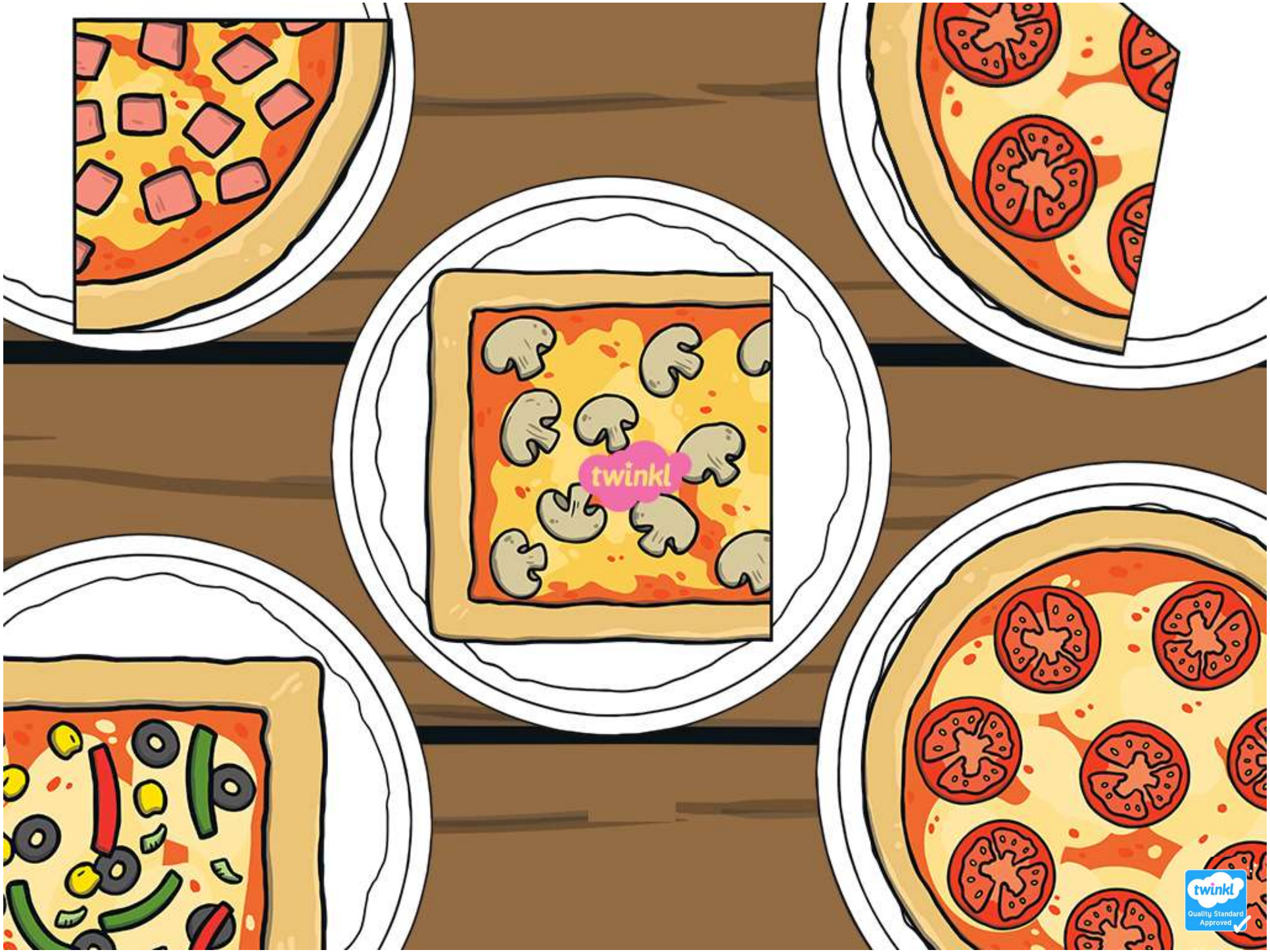

3 sheep and 1 horse

twinkl
twinkl
Quality Standard
Approved