Maths Task - 21.5.20

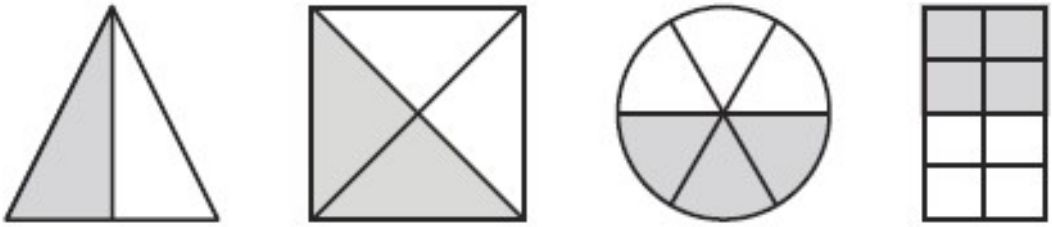

One half of each of these shapes is shaded. Do you agree? Why?

What number is half of 2? _____

What number is half of 4? _____

What number is half of 6? _____

What number is half of 8? _____

What number is half of 10? _____

What number is half of 20? _____

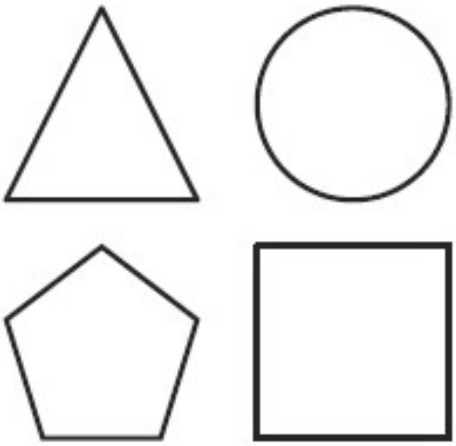

Colour one half of each of these shapes:

Colour one half of each of these groups of animals:

a.

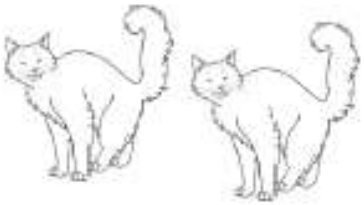

b.

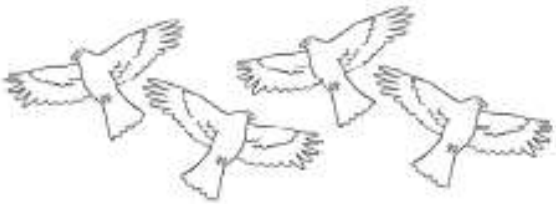

c.

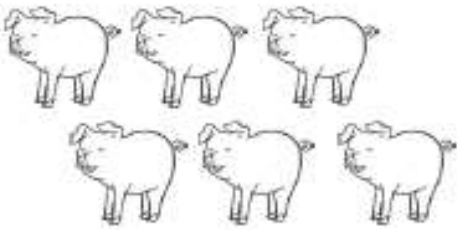

d.

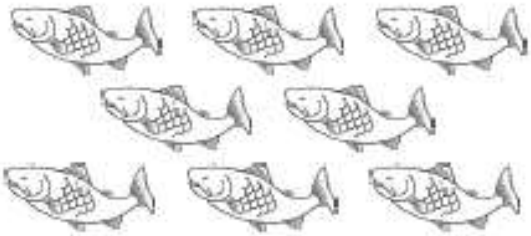

One quarter of each of these shapes is shaded. Do you agree? Why?

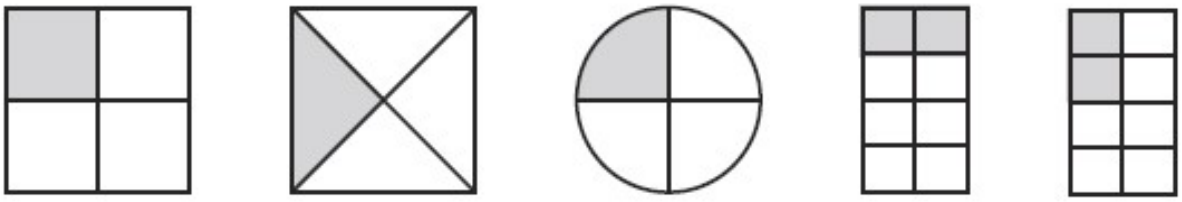

Draw or use items from around you home to help you work out the answers to these.

What number is a quarter of 4? _____

What number is a quarter of 8? _____

What number is a quarter of 12? _____

What number is a quarter of 16? _____

What number is a quarter of 20? _____

What number is a quarter of 40? _____

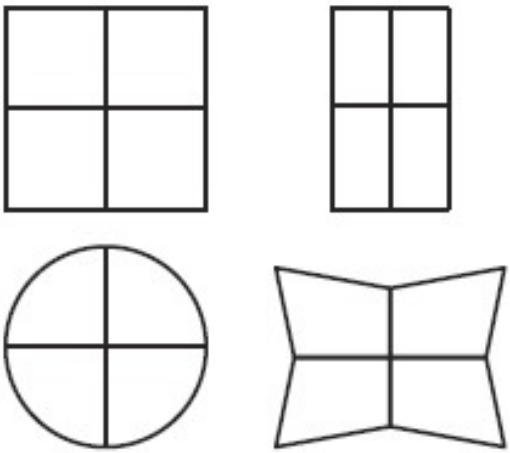

Colour one quarter of each of these shapes:

Colour one quarter of each of these groups of animals:

a.

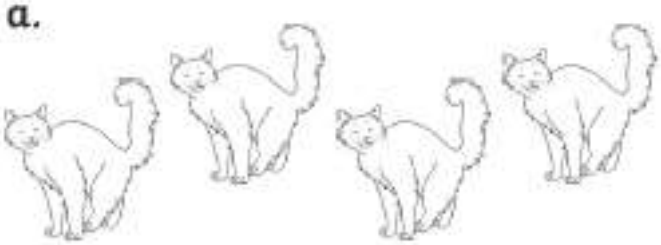

b.

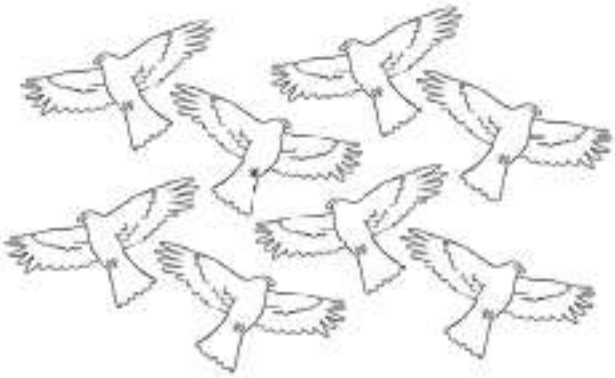

c.

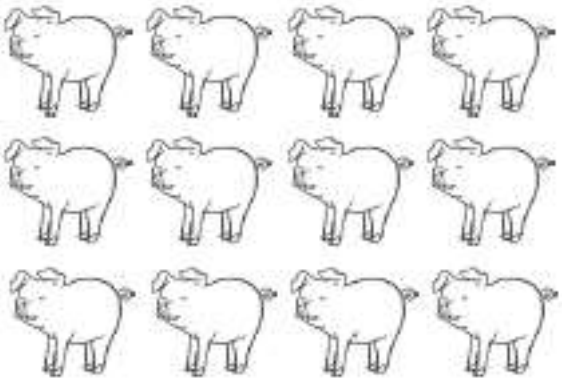