1. Complete the following number sequence:

40, 50, 60, 70, 80, _____ , _____

2.

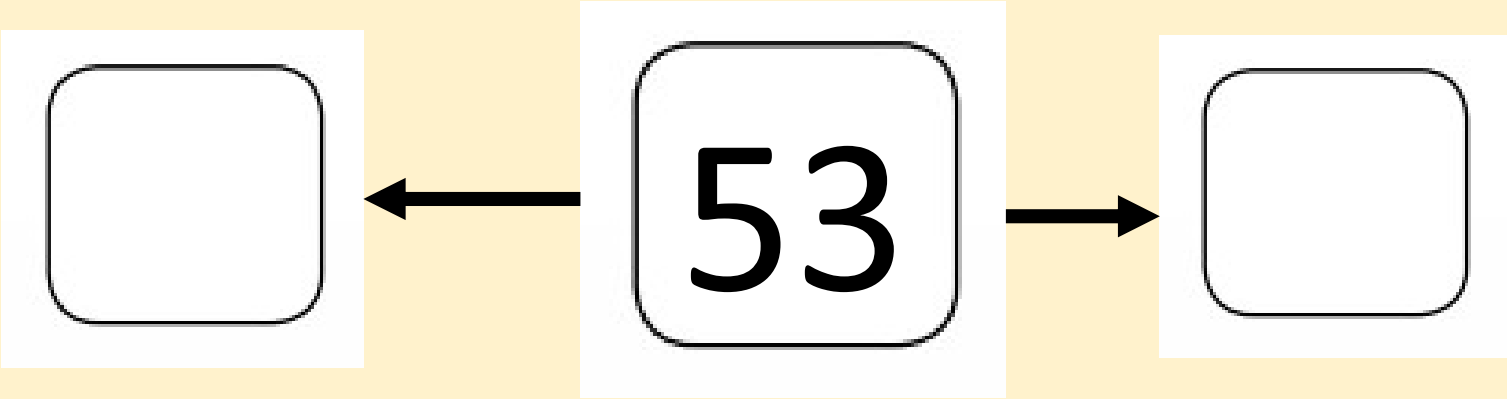

Write the number that is one more and one less than 53

3. Have a look at the months of the year on your sheet. One is missing from this sequence. Which month is missing?

July, August, _____, October, November

4.

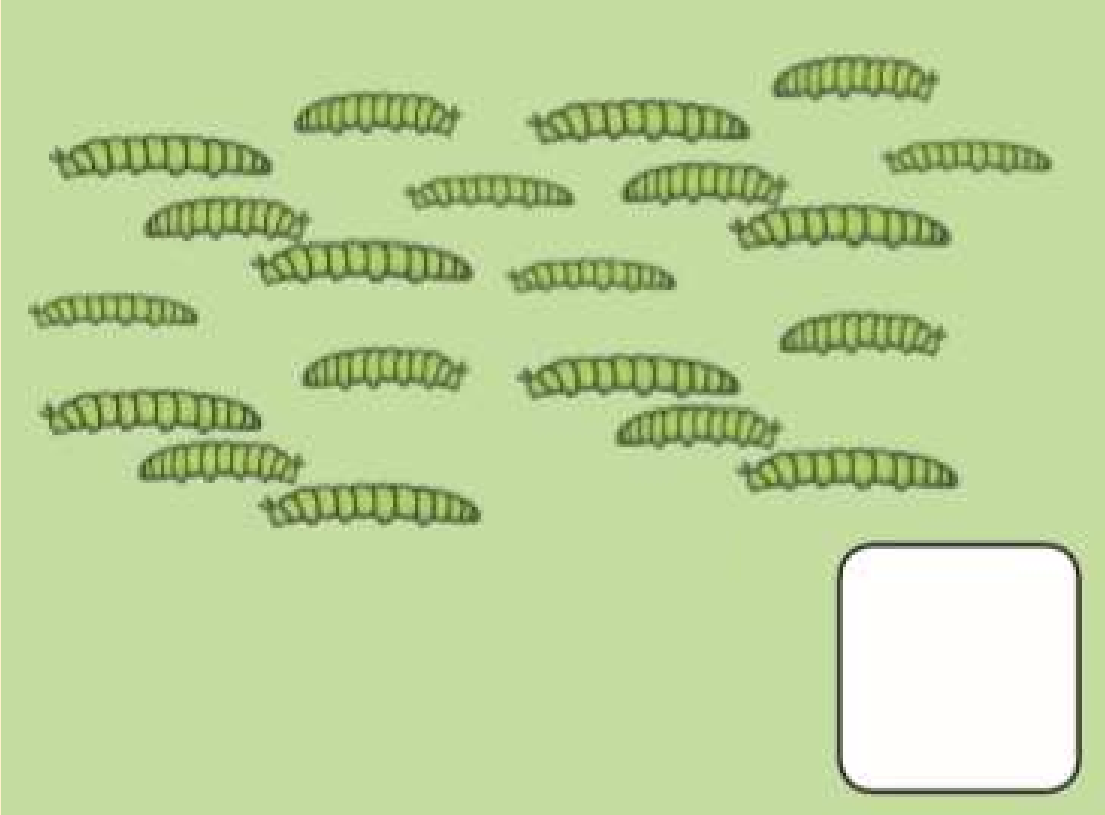

There are 20 caterpillars in the garden. 15 of them turn into butterflies. How many are left as caterpillars?

5.

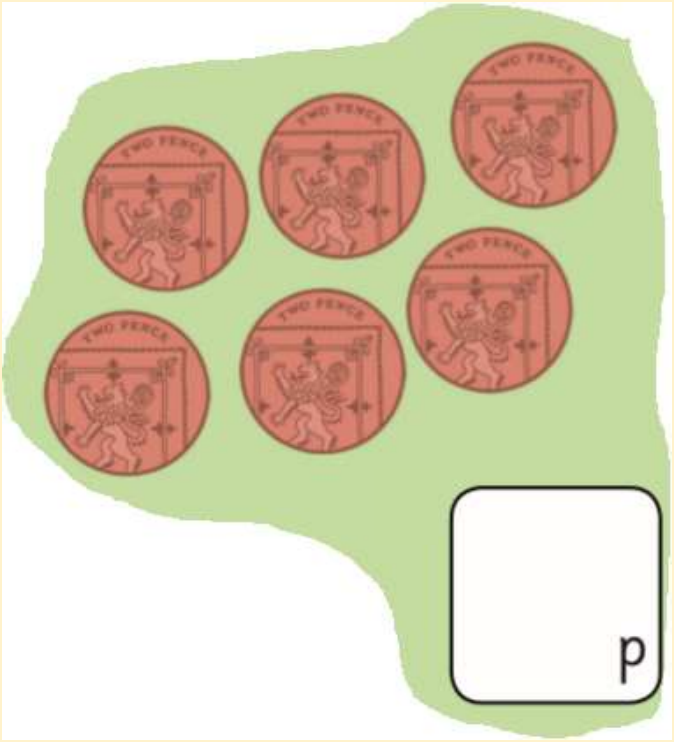

Have a look at the coins below. How much money is there?

6.

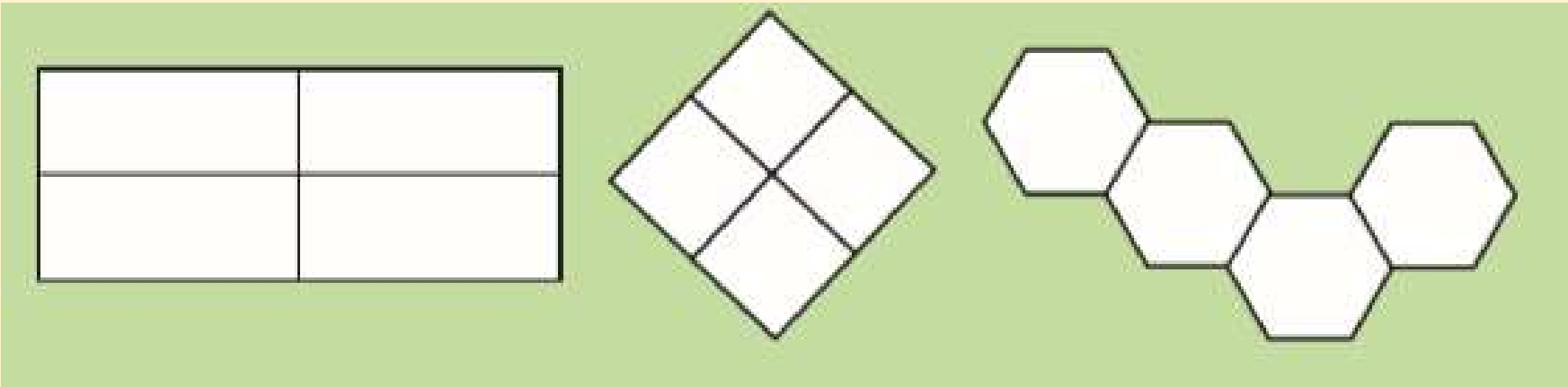

Colour in 1 quarter of each of these shapes.

7.

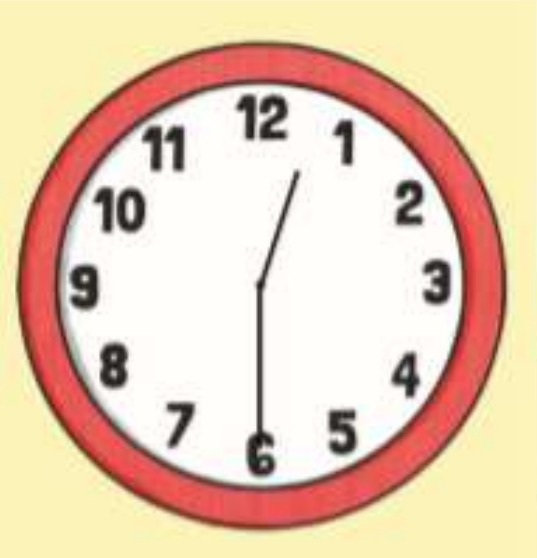

Have a look at the clock below. What time is on the clock?

8.

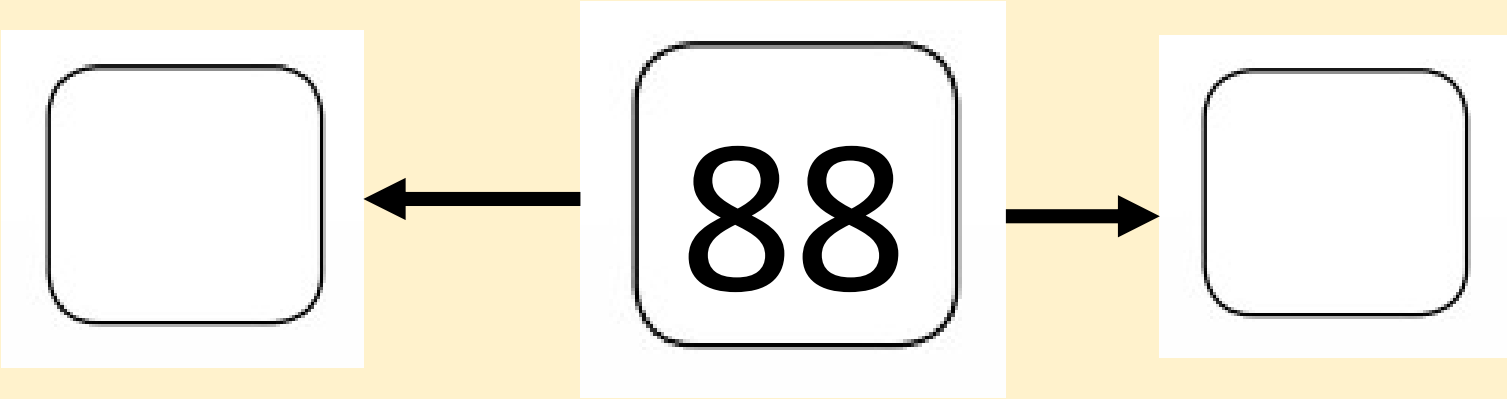

Write the number that is one more and one less than 88.

9. Join the numbers to the correct words.

4	five
14	six
5	fourteen
6	four

10.

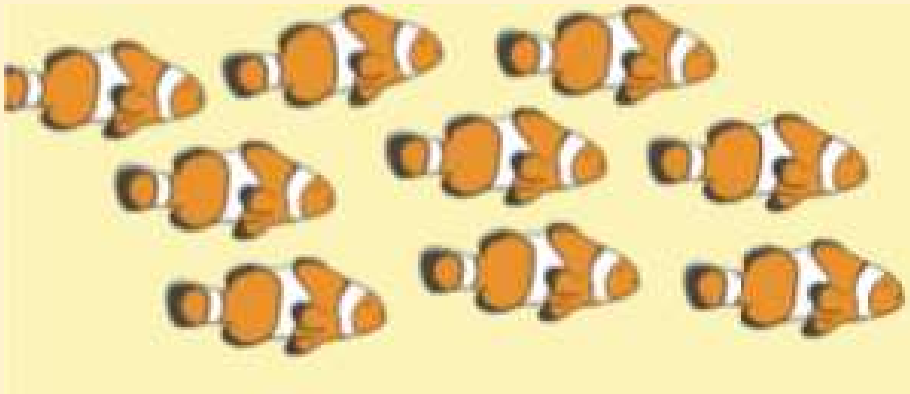

There are 9 fish in the sea. 9 more come and join them. How many are there altogether now?

11.

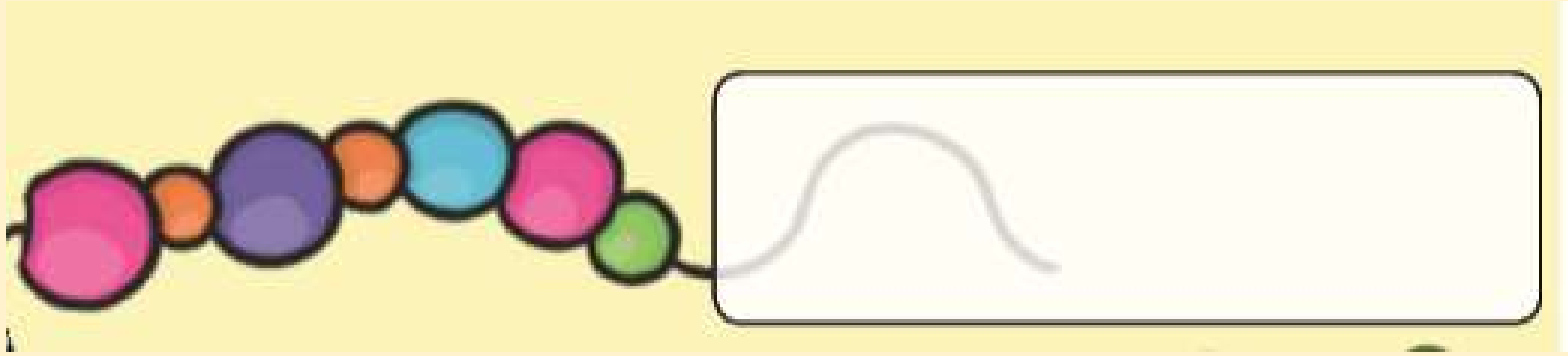

I would like 20 beads. I have already drawn some. Can you add more to give me a total of 20?