Think together

1

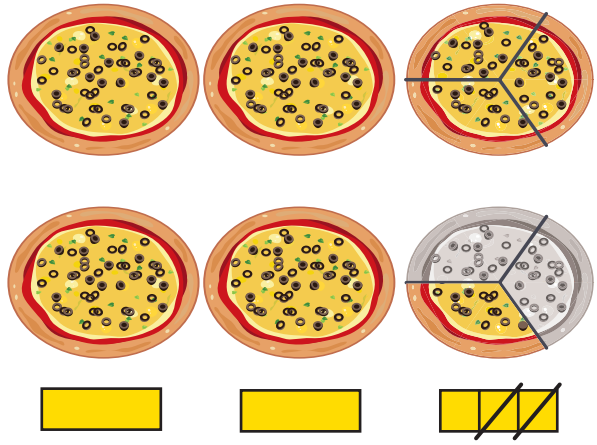

Holly cooks 3 pizzas for her family. She eats $\frac{2}{3}$ of a pizza.

How many pizzas does she have left?

$$3 - \frac{2}{3} = 2\frac{\square}{\square} - \frac{\square}{\square}$$

$$= \square\frac{\square}{\square}$$

Holly has $\square\frac{\square}{\square}$ pizzas left for her family.

2

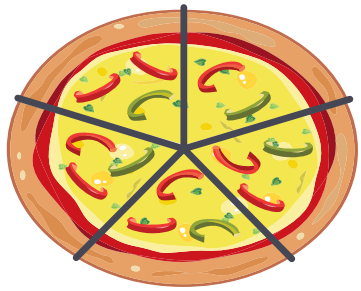

Abdul orders 8 pizzas for a party.

He eats $\frac{3}{5}$ of a pizza before his friends arrive.

How many pizzas are left for his friends?

$$8 - \frac{\square}{\square} = \square\frac{\square}{\square} - \frac{\square}{\square}$$

$$= \square\frac{\square}{\square}$$

There are $\square\frac{\square}{\square}$ pizzas left for Abdul's friends.

© Pearson Education Ltd 2018

CHALLENGE

3 There are 5 cheese and tomato pizzas and 5 mushroom pizzas for a party.

Each pizza is cut into 7 slices.

a)

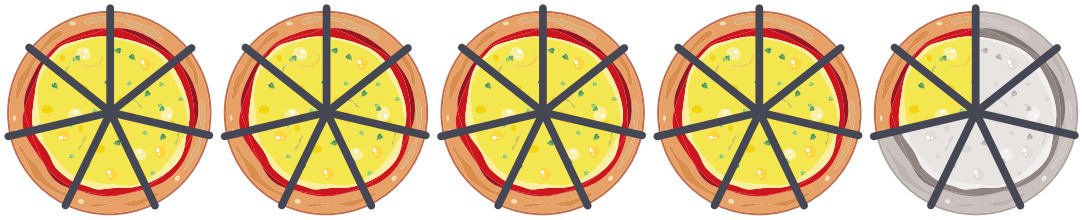

Some of the cheese and tomato pizza is eaten.

There are $4\frac{2}{7}$ cheese and tomato pizzas remaining.

What fraction of cheese and tomato pizza has been eaten?

$\frac{\square}{\square}$ of a cheese and tomato pizza has been eaten.

b)

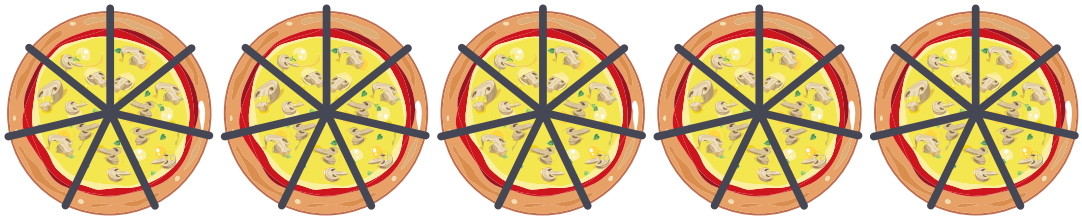

Some mushroom pizza is eaten by 2 people.

There are now $4\frac{2}{7}$ mushroom pizzas left.

How much mushroom pizza has been eaten?

How many ways could it have been shared between 2 people?

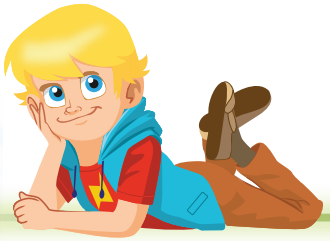

I will use fraction strips to represent the pizzas.

© Pearson Education Ltd 2018

→ Practice book 4B p100