A Bit Stuck?

Converting times

Can you convert between analogue, 12-hour digital and 24-hour digital clocks?
Write in the missing times in each format.

Analogue clock	*Digital 12-hour format*	*Digital 24-hour format*
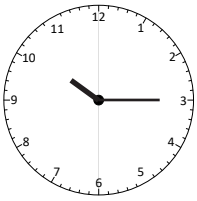	*10:15 am*	
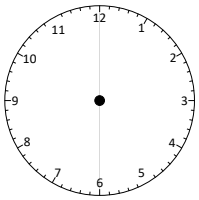	*8:45 am*	*08:45*
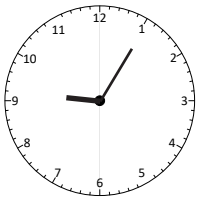		
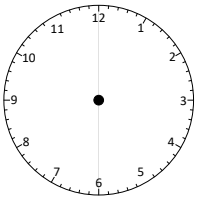	*2:35 pm*	
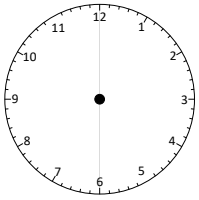		*13:20*
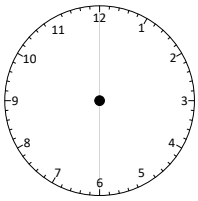	*10:40 pm*	

Challenge

Can you arrange the 8 times in order throughout the day?

© Hamilton Trust. Explore more Hamilton Trust Learning Materials at https://wrht.org.uk/hamilton