1. Complete the following number sequence:

54, 56, 58, ____, ____

2.

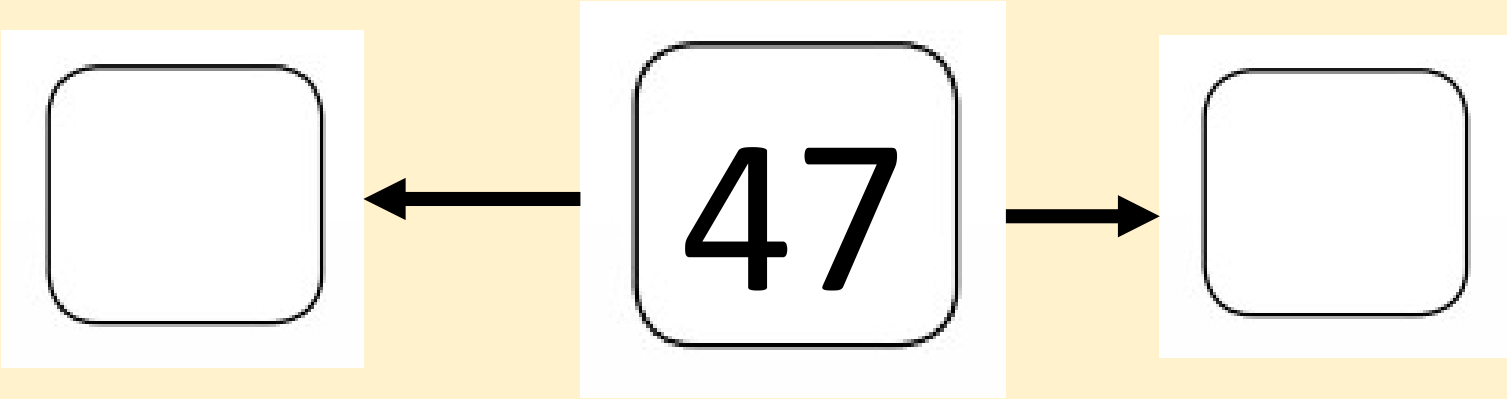

Write the number that is one more and one less than 47

3. Have a look at the months of the year on your sheet. One is missing from this sequence. Which month is missing?

June, July, August, September, _____

4. Write the number 15 in words.

5.

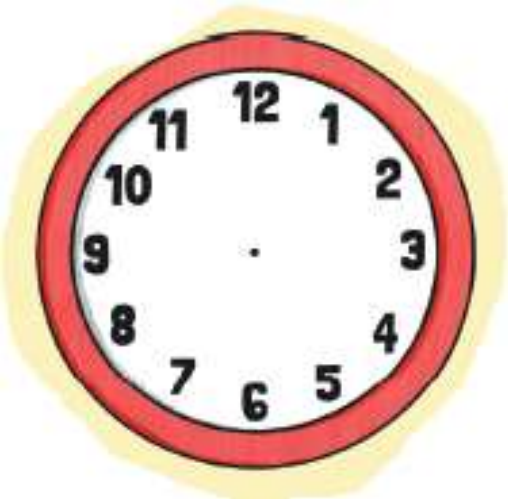

Draw the clock hands on to show 6 o'clock.

6.

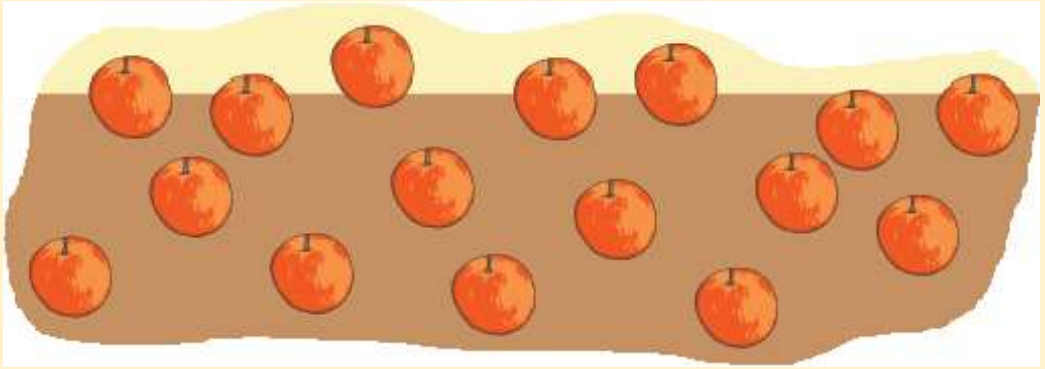

Below you can see 16 apples. Can you share them into four equal groups?

5.

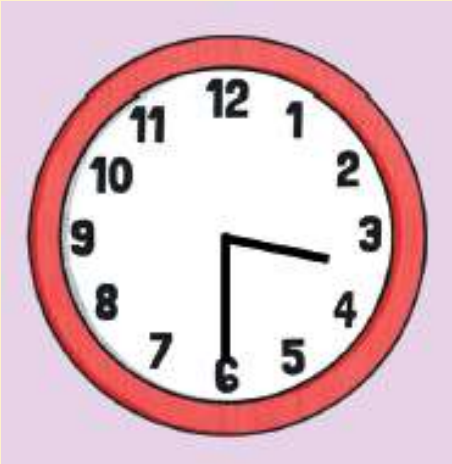

Look at the clock below. What time is it?

7.

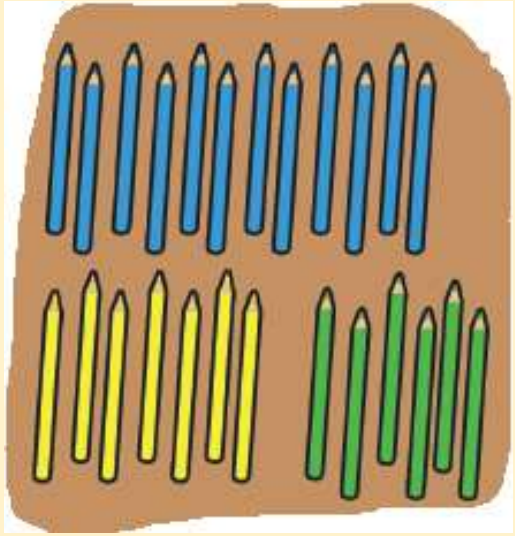

There are 12 blue pencils, 7 yellow pencils and 6 green pencils on the desk. How many pencils is that altogether?

12 + 7 + 6 = ☐

☐

8.

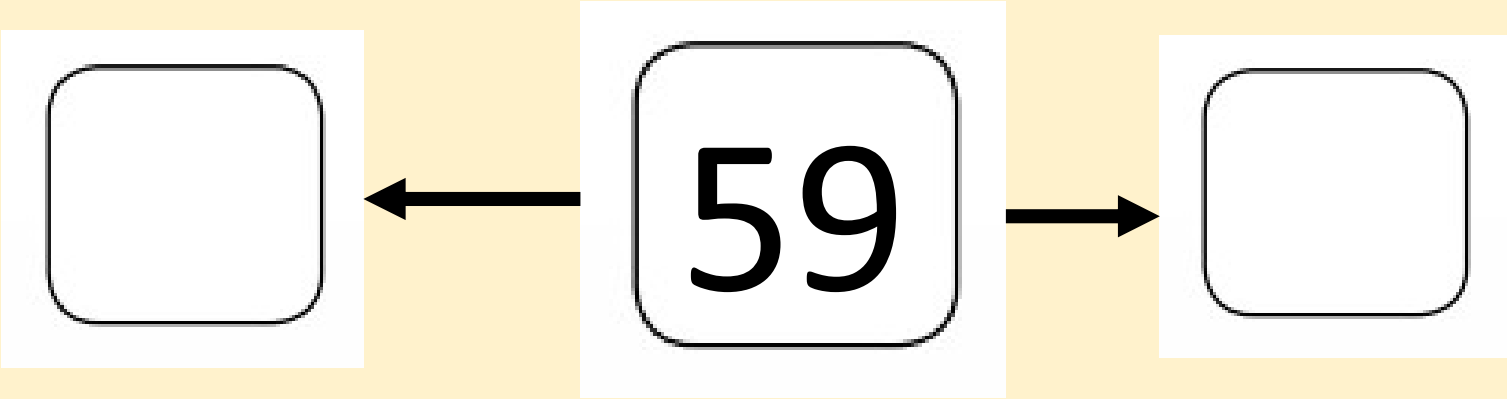

Write the number that is one more and one less than 59.

9.

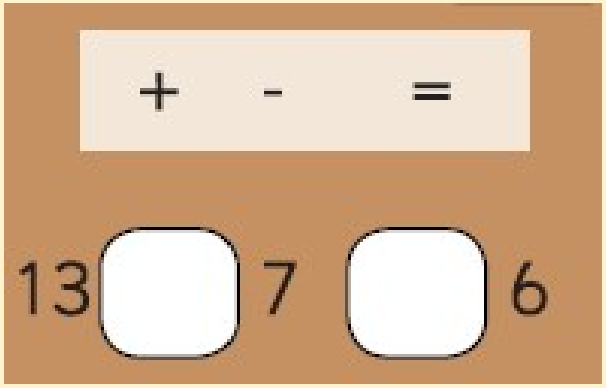

Put the symbols in the correct place.

10.

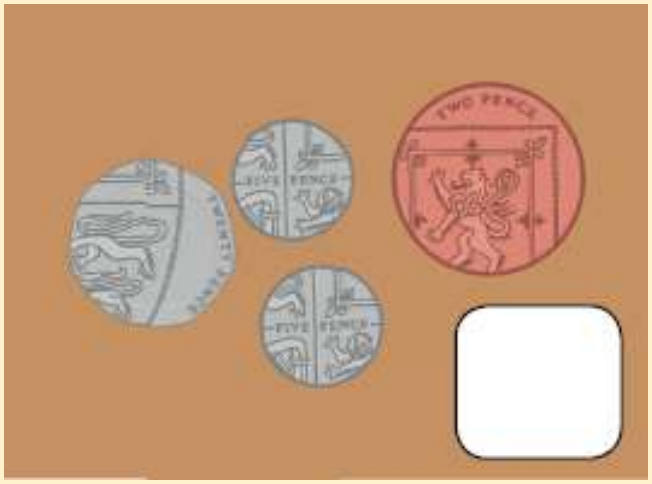

How much money can you count below?

11.

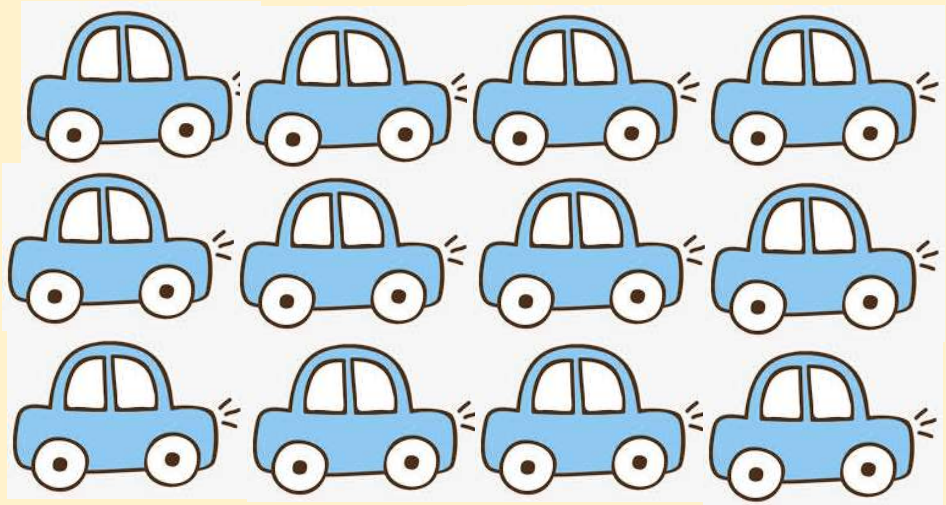

First there were 12 cars. Then 7 more arrived. How many cars are there altogether?