17.06.2020
L.O: To subtract two 2 digit numbers.

Use a preferred method to solve the below questions. Explain how you have worked out the answer and reasons for your chosen method.

6a.

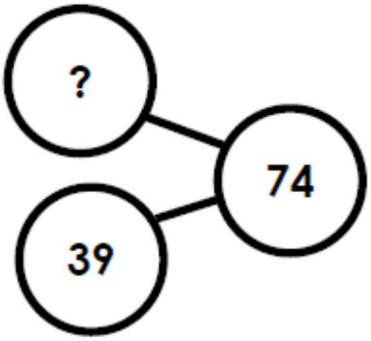

Complete the part whole model.

7a. Use Base 10 or a place value chart to calculate the missing value.

66	
?	27

8a. True or false?

$$25 = 41 - 26$$

17.06.2020
L.O: To subtract two 2 digit numbers.

Spot the mistakes! Once you have worked out the mistakes, work out the answers and show your thinking on a number line.

6a.

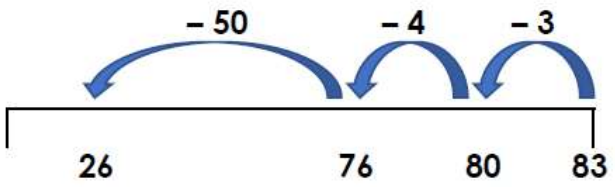

Abdul is using a number line to solve 83 – 54.

What mistake has he made?

6b.

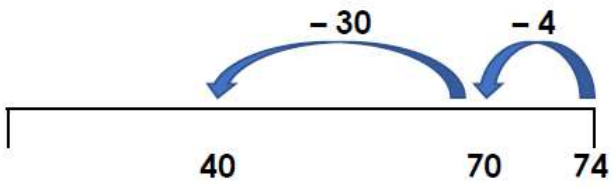

Romeo is using a number line to solve 74 – 38.

What mistake has he made?

Answers:

6a. **Abdul has subtracted 7 ones. He should have only subtracted 4 ones. The correct answer should be 29.**

6b. **Romeo has not subtracted the 4 ones that makes up the other part of 8 ones. The correct answer should be 36.**