1. Complete the following number sequence:

115, 110, 105, ____ , ____

2.

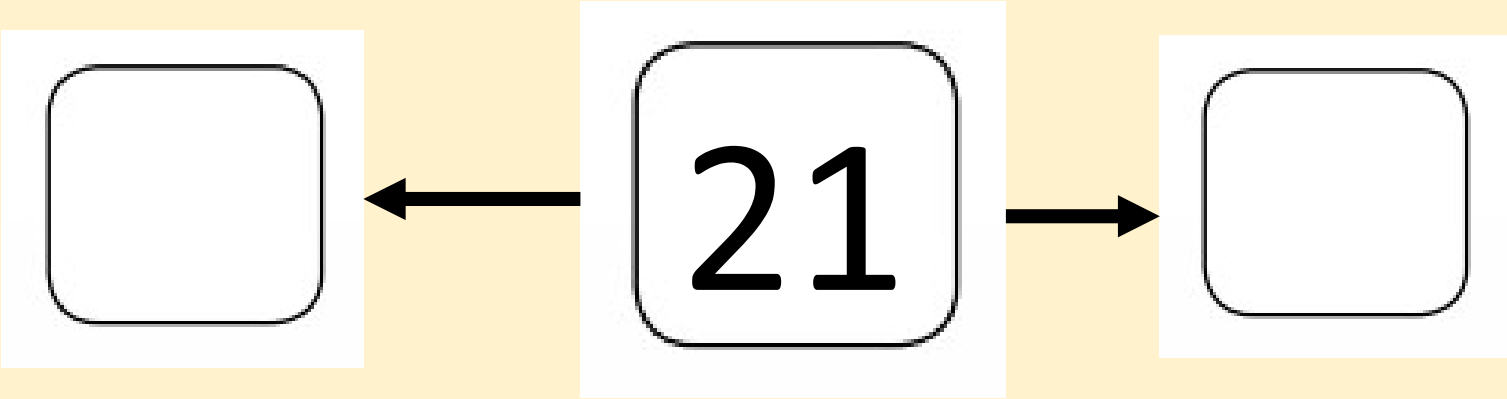

Write the number that is one more and one less than 21.

3. Have a look at the days of the week on your sheet. One is missing from this sequence. Which day is missing?

Friday, Saturday, Sunday, Monday, _____

4.

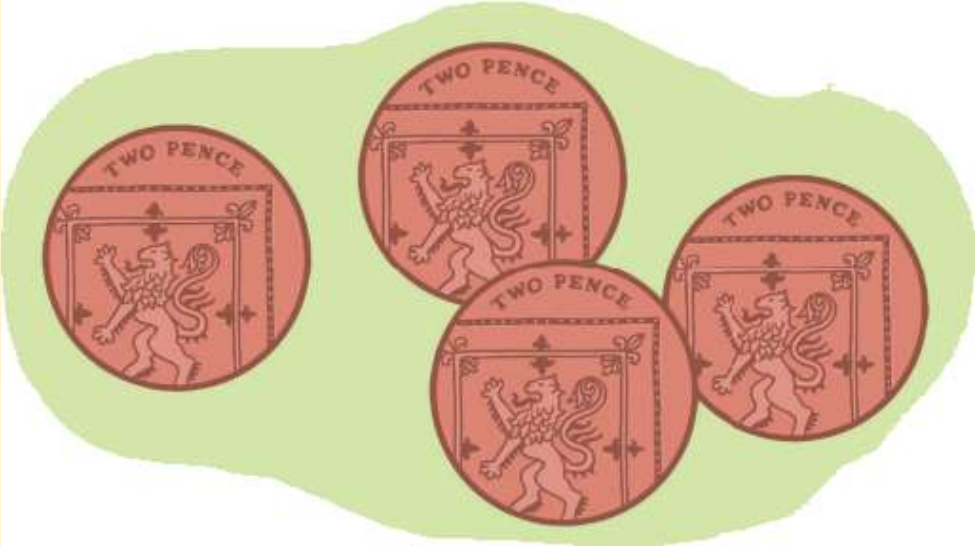

What is half of the amount of money on your sheet?

5.

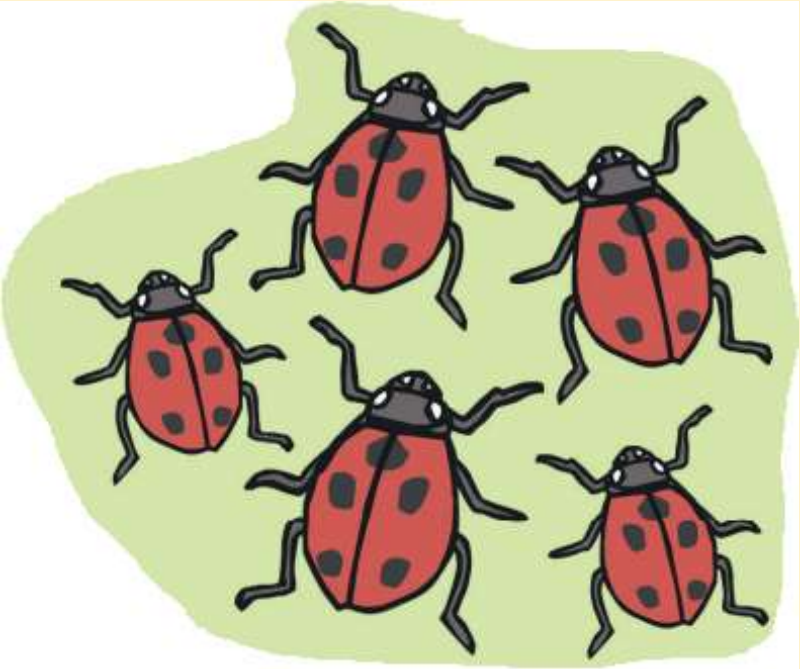

There are 5 spots on each ladybird. There are 5 ladybirds. How many spots are there in total?

6.

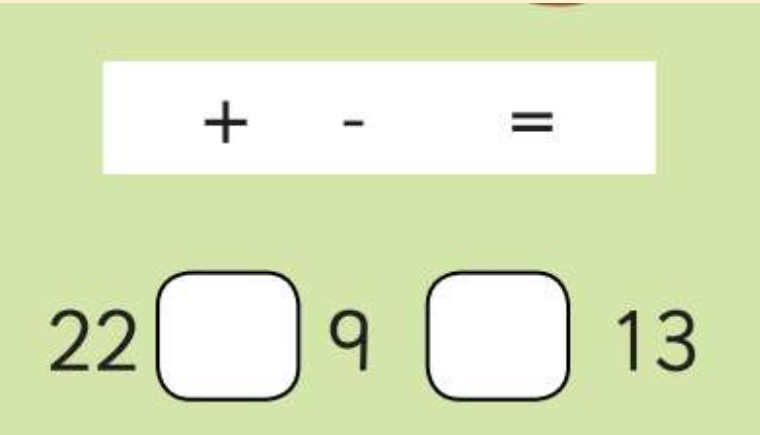

Put the symbols in the correct place.

7.

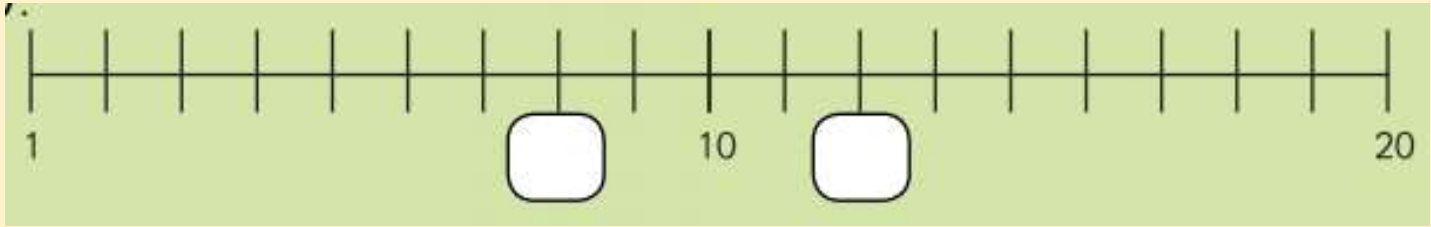

On your sheet you can see a number line. Which <u>numbers</u> are missing from the boxes on the number line? Write them in the boxes.

8. Fill in the number sequence:

☐, ☐, ☐, 40, 50, 60

9.

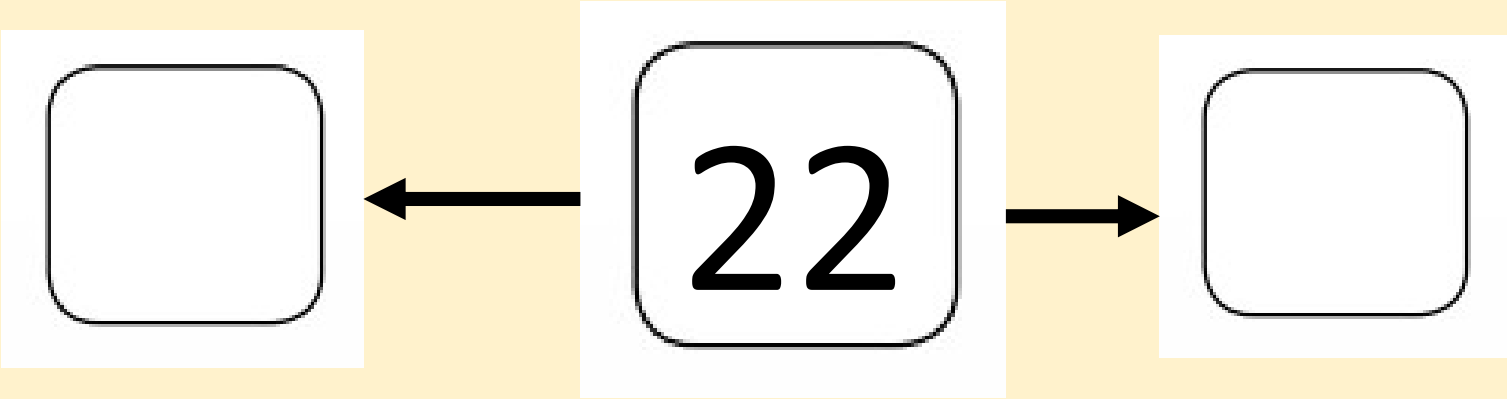

Write the number that is two more and two less than 22.

10.

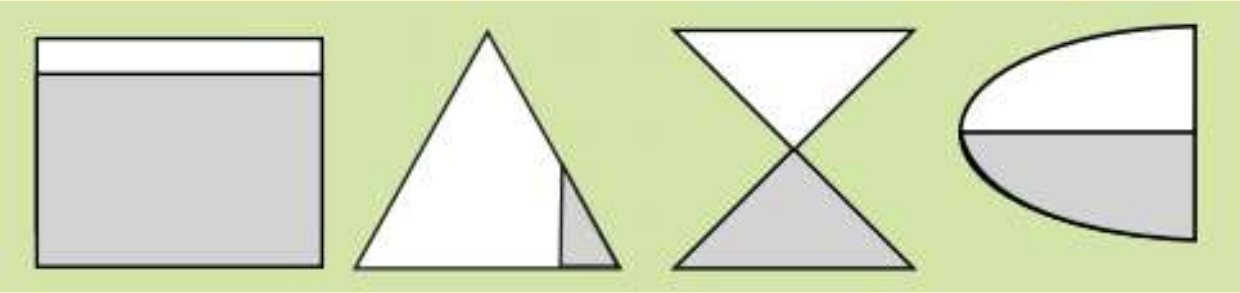

Put a ring around the shapes that have $\frac{1}{2}$ shaded.