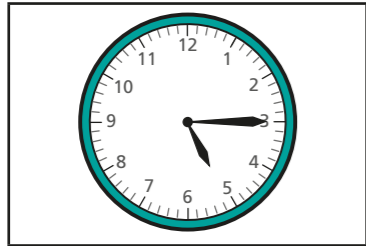
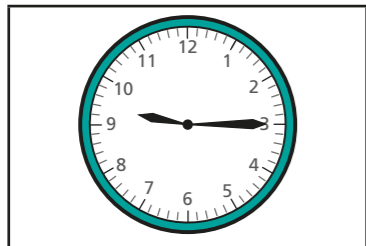


Quarter past and quarter to


1 Match the clocks to the times.




quarter past 1



quarter past 12



quarter past 9

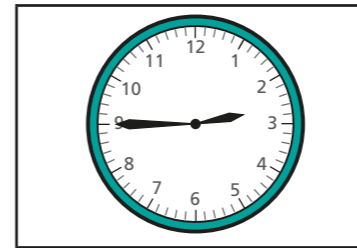


quarter past 5

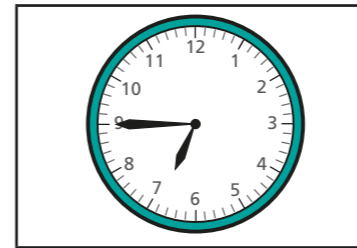
Complete the sentence.

At quarter past, the minute hand points to

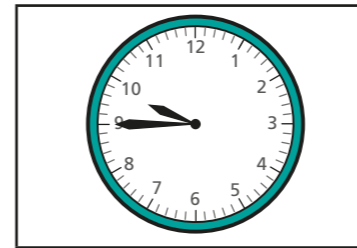
2 Match the clocks to the times.



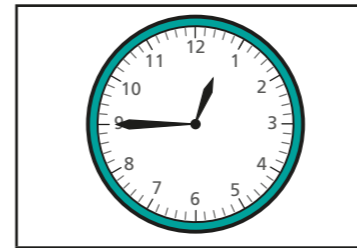
quarter to 10



quarter to 1



quarter to 7



quarter to 3

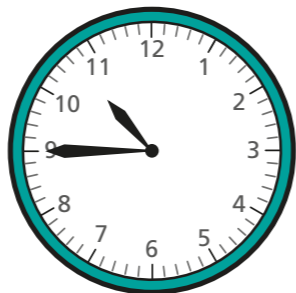
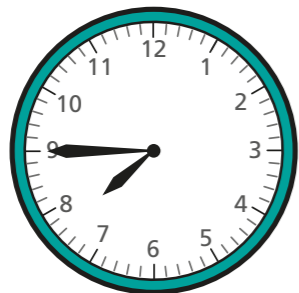
Complete the sentence.

At quarter to, the minute hand points to

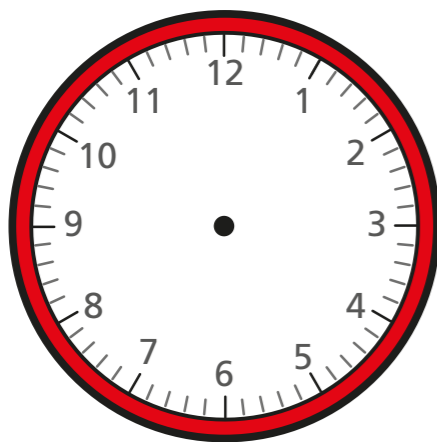
3 Write the time shown on each clock.
Use the word bank to help you.

quarter to

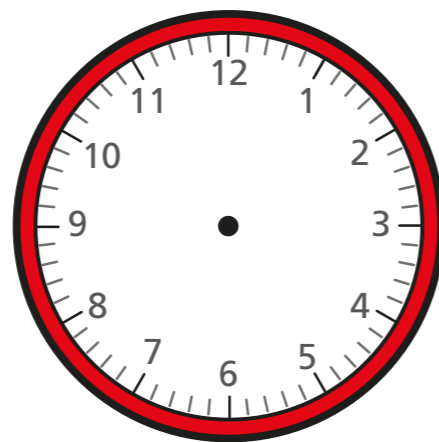
quarter past



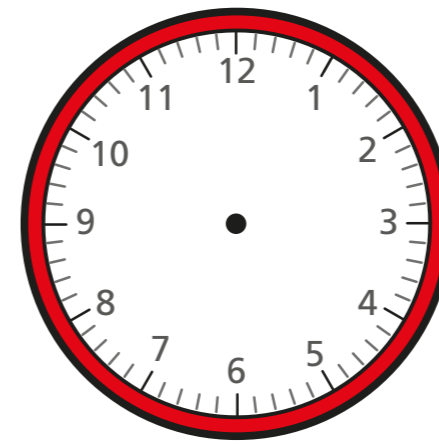
4 Draw hands to show the time on each clock.



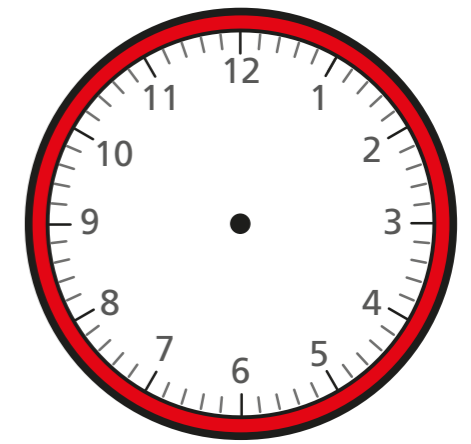
quarter past 11



quarter past 3





quarter to 4




quarter to 1

5 The clocks have no numerals.



a)



You can still work out what time they show.

Why does Dora think this?

b) Write what time each clock shows.

