Compare objects within 50

1

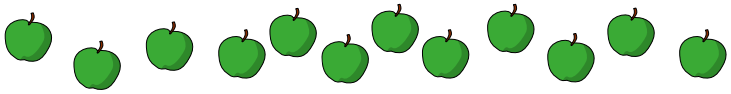

a) Draw counters to show the apples.

b)

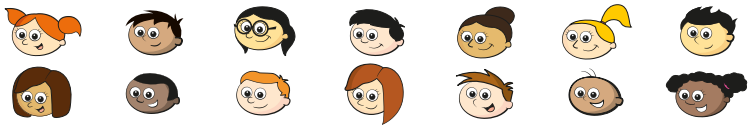

Draw counters to show the children.

c) Complete the sentences.

There are ☐ apples.

There are ☐ children.

There are fewer _____ than

_____

d)

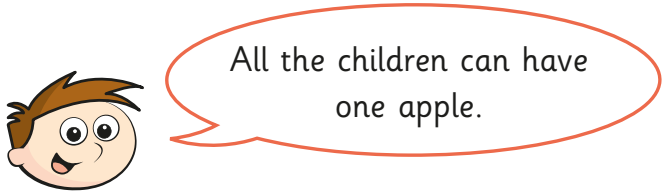

Is Teddy correct?

2 Draw counters to make the statements true.

a)

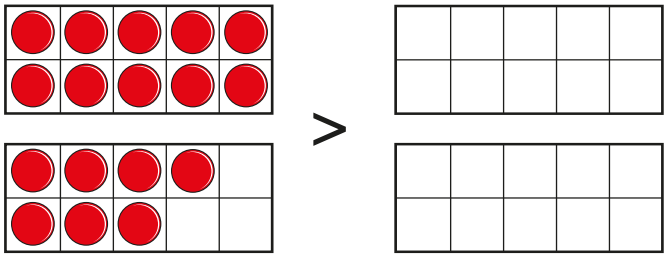

b)

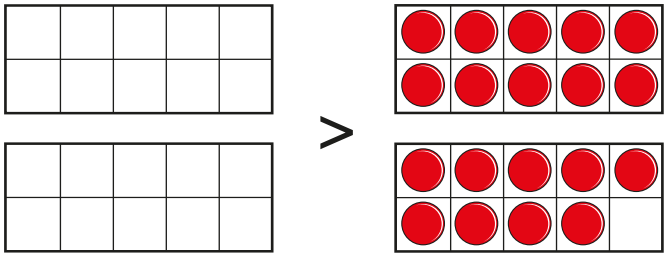

c)

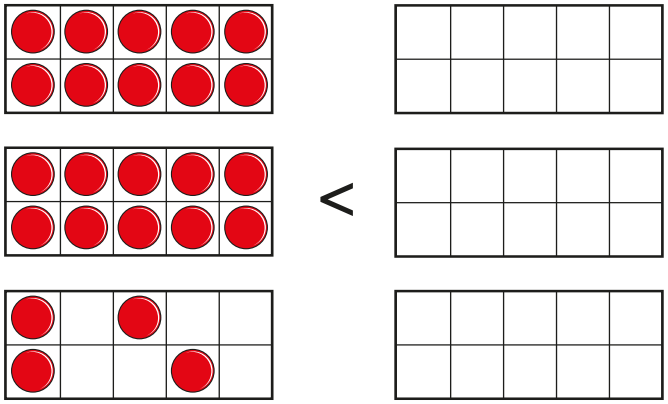

d)

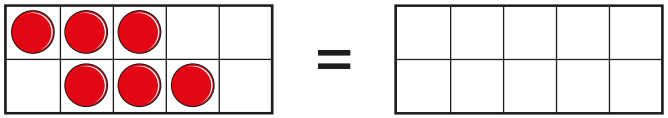

Is there more than one answer for each?

© White Rose Maths 2019