Tell the Time: Writing the Time

Write the time shown on each clock.

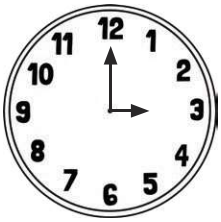

_____

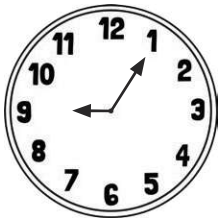

_____

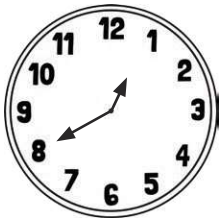

_____

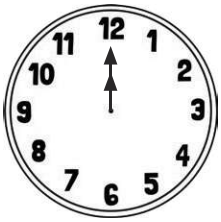

_____

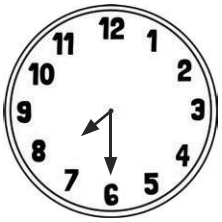

_____

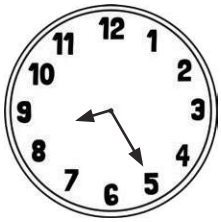

_____

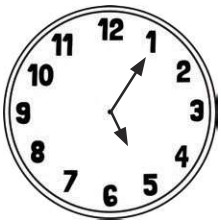

_____

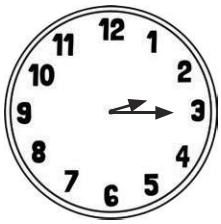

_____

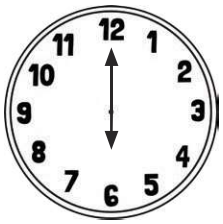

_____

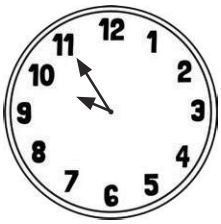

_____

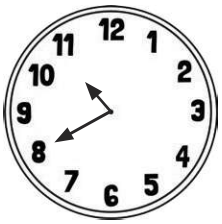

_____

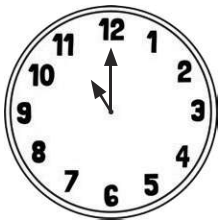

_____

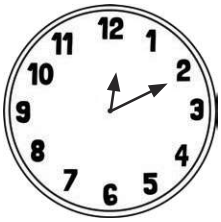

_____

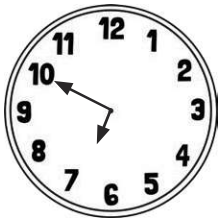

_____

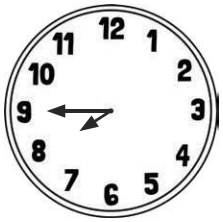

_____

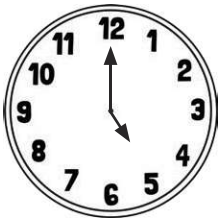

_____

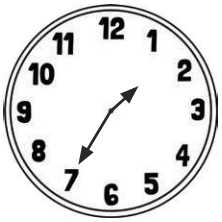

_____

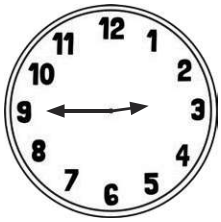

_____

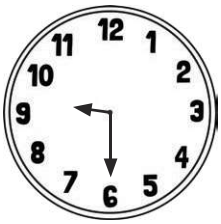

_____

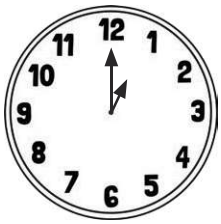

_____

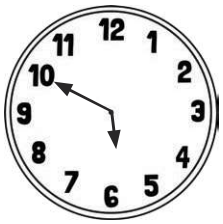

_____

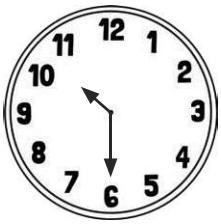

_____

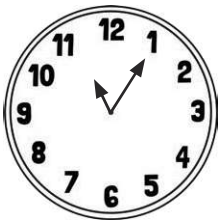

_____

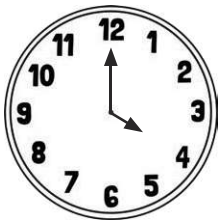

_____

visit twinkl.com

Tell the Time: Drawing the Time

Draw the time on each clock.

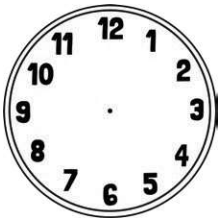

9 o'clock

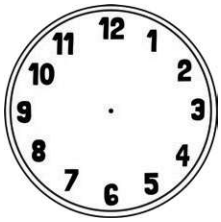

half past 3

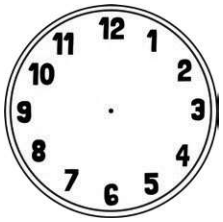

10 to 5

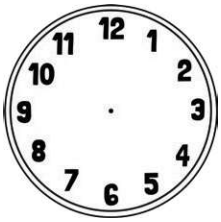

25 past 4

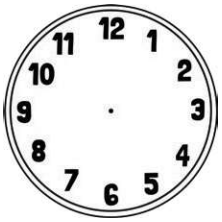

quarter past 2

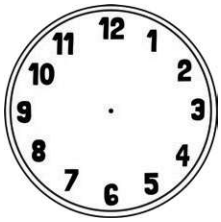

half past 12

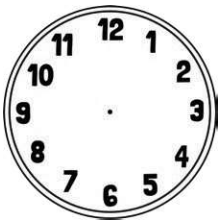

20 to 11

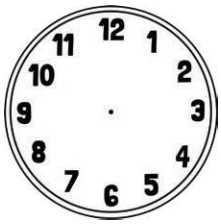

3 o'clock

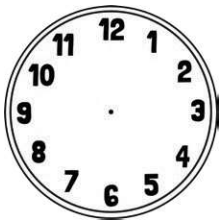

half past 9

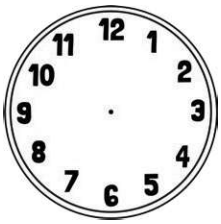

25 to 5

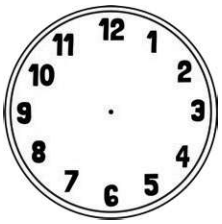

quarter to 1

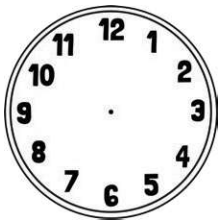

10 to 7

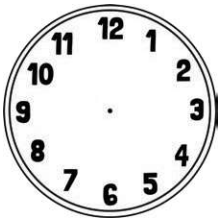

quarter to 8

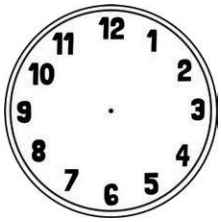

10 o'clock

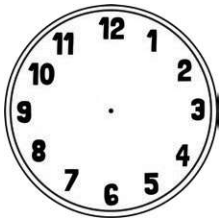

half past 6

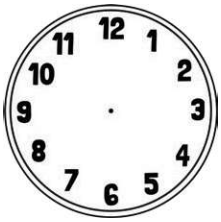

25 to 1

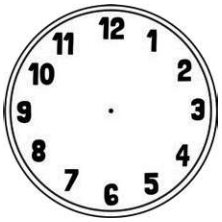

half past 7

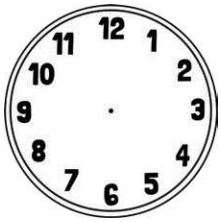

quarter past 8

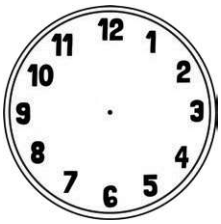

20 to 10

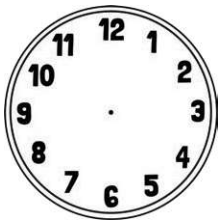

20 past 12

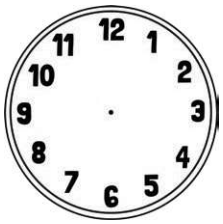

25 past 11

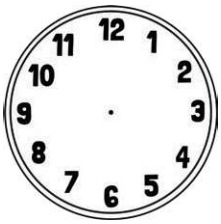

10 to 4

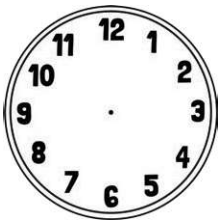

half past 6

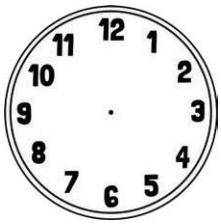

2 o'clock

visit twinkl.com