1.

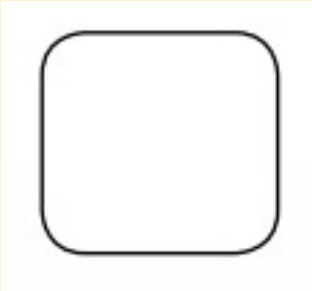

14 subtract 10.

2.

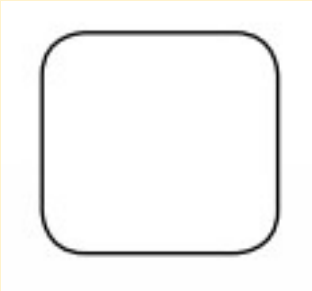

Jack brought 60 cupcakes to school. Florence brought in 7 more. How many cupcakes are there altogether?

3. Have a look at the months of the year on your sheet. One is missing from this sequence. Which month is missing?

February, March, April, May, _____

4.

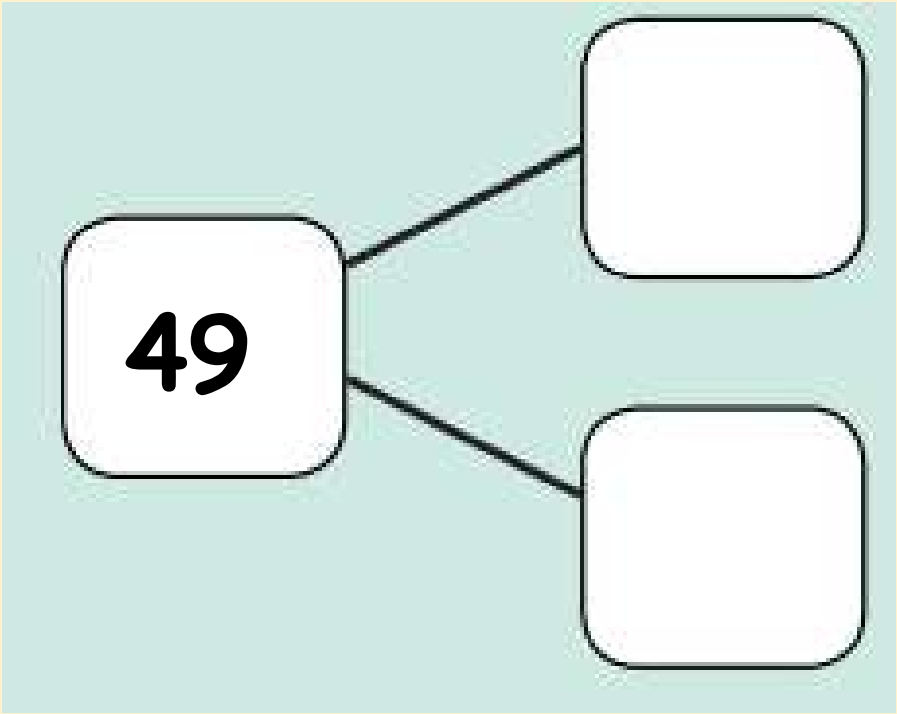

Can you think of two numbers that you can add together to make 49?

5.

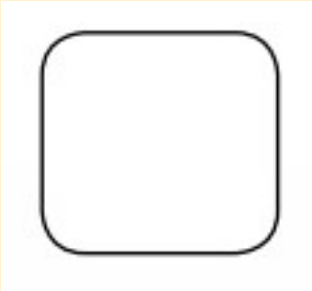

Write down the number ninety-five.

6.

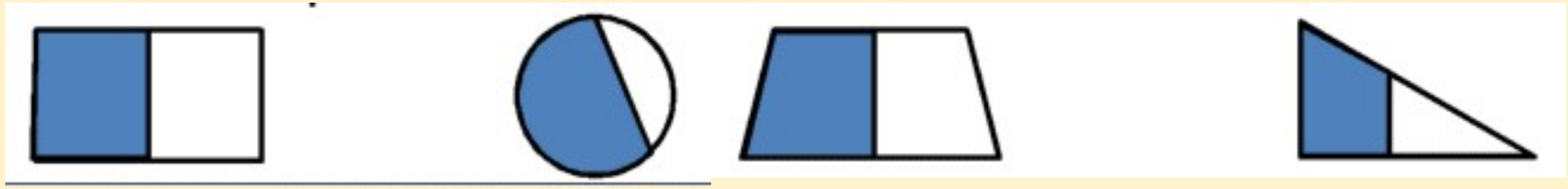

Tick the shapes that have half shaded.

7.

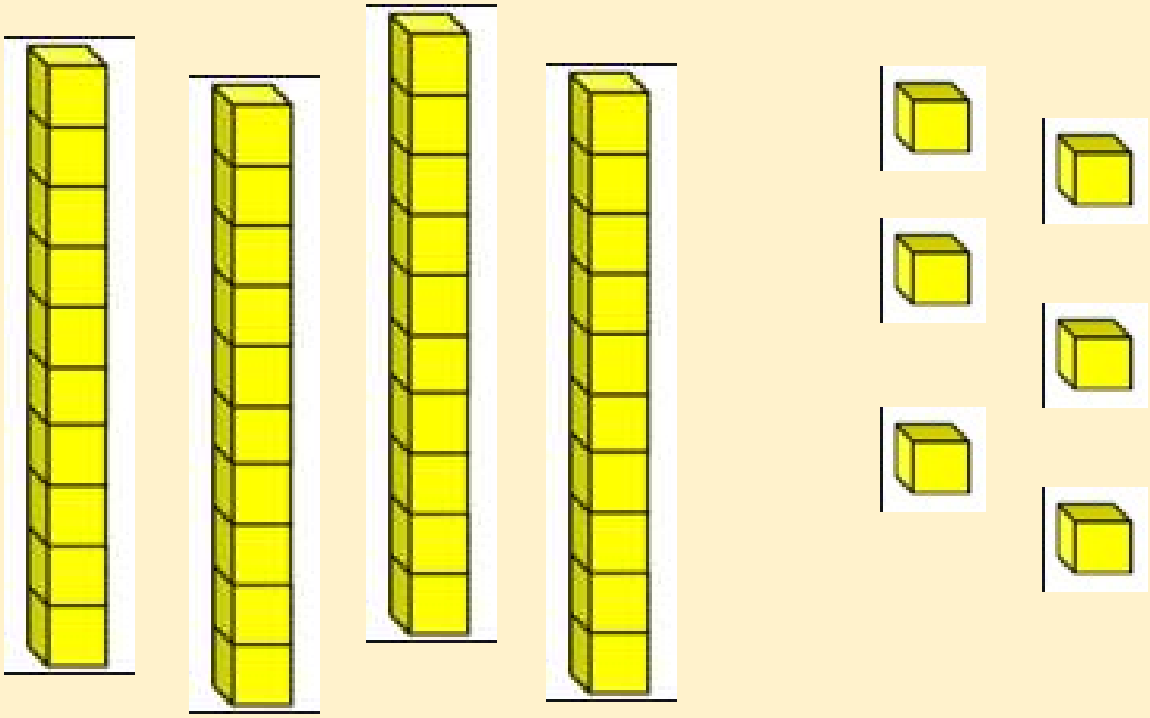

What number is shown?

8. Circle the smallest number. Now tick the biggest number.

72 81 68 59 93

9. Fill in the missing number.

$$20 - \square = 3$$

10. If we are counting up in 5s. Circle the numbers will we say

32	10	15
18	52	30