Jack and the Beanstalk Missing Numbers Counting in 2s

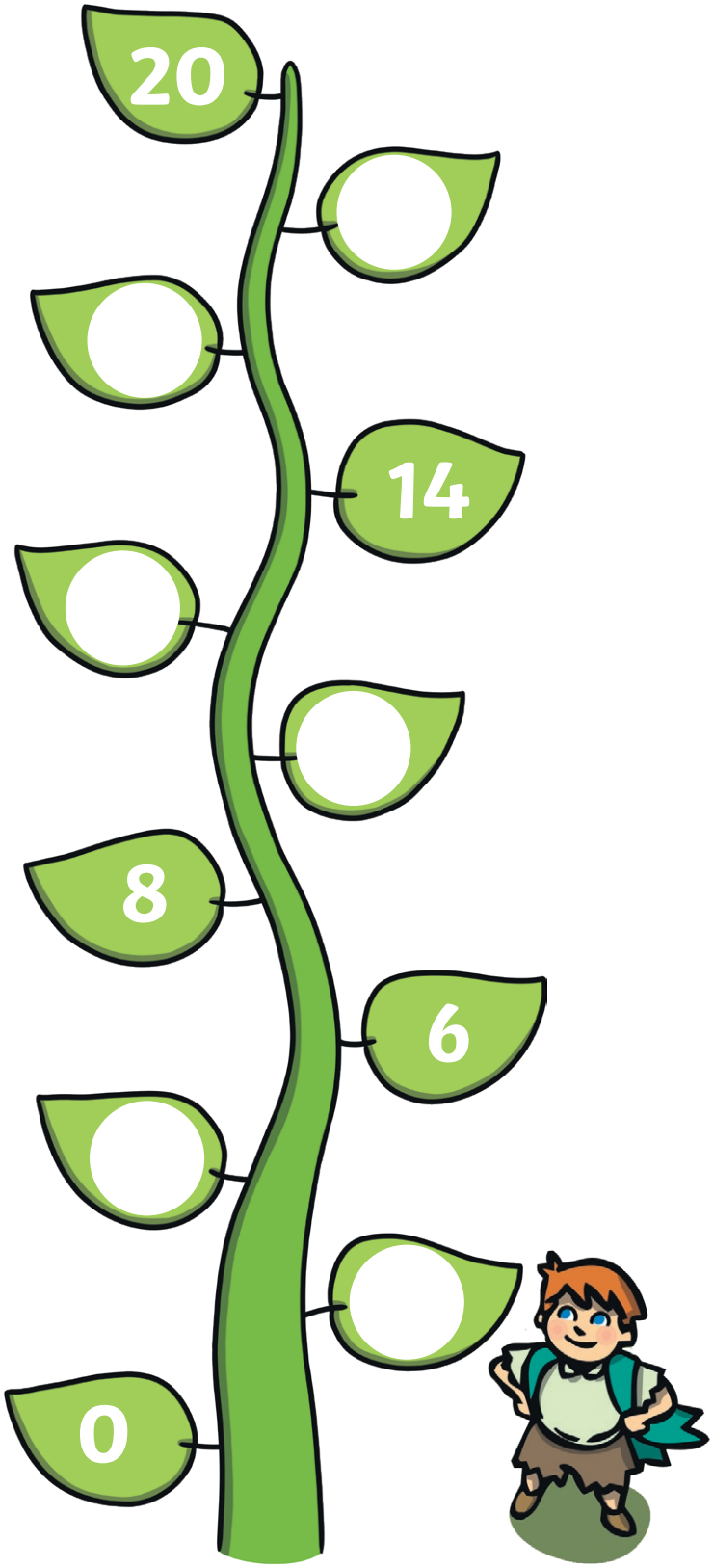

Help Jack climb the beanstalk by writing the missing multiples of 2 on the leaves. Remember to use all the leaves.

visit twinkl.com

Jack and the Beanstalk Missing Numbers Counting in 5s

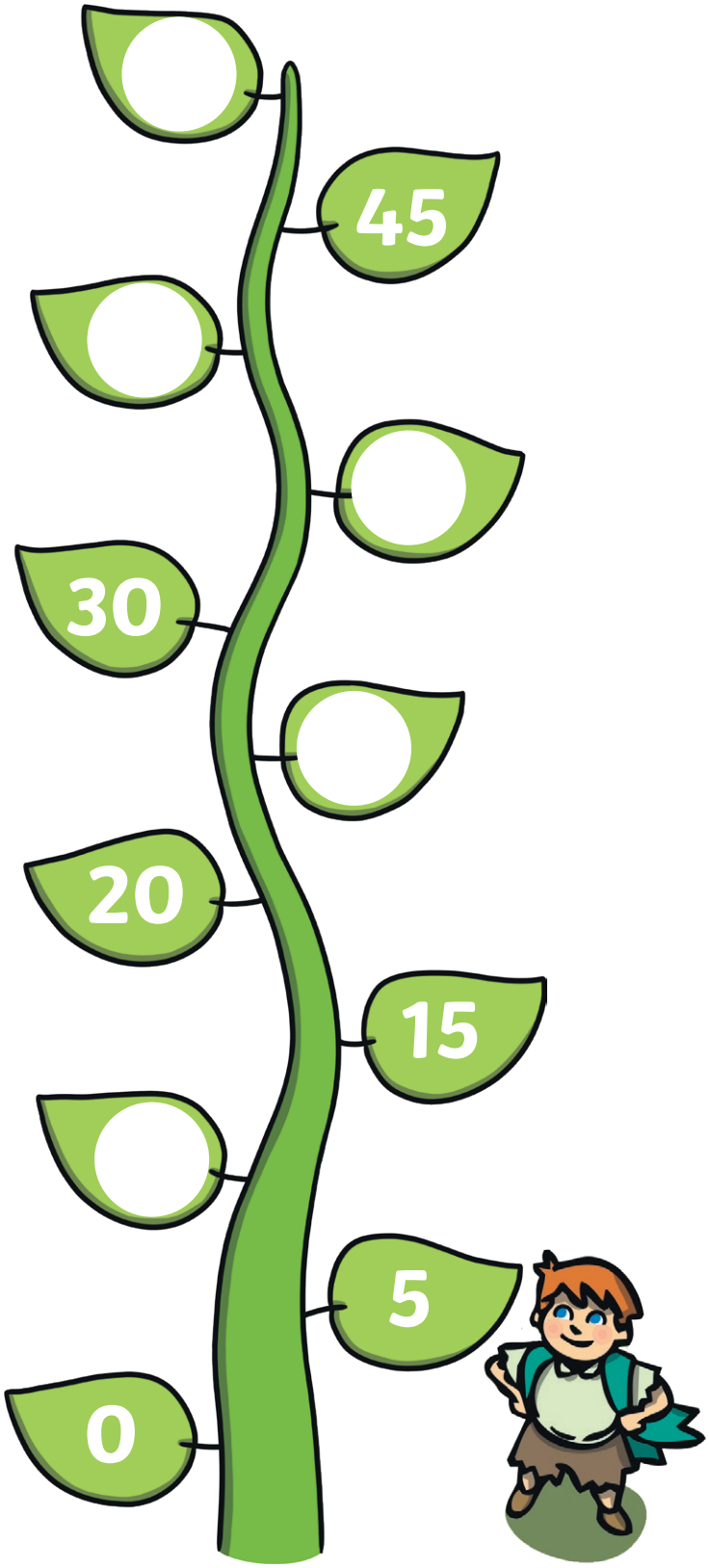

Help Jack climb the beanstalk by writing the missing multiples of 5 on the leaves. Remember to use all the leaves.

visit twinkl.com

Jack and the Beanstalk Missing Numbers Counting in 10s

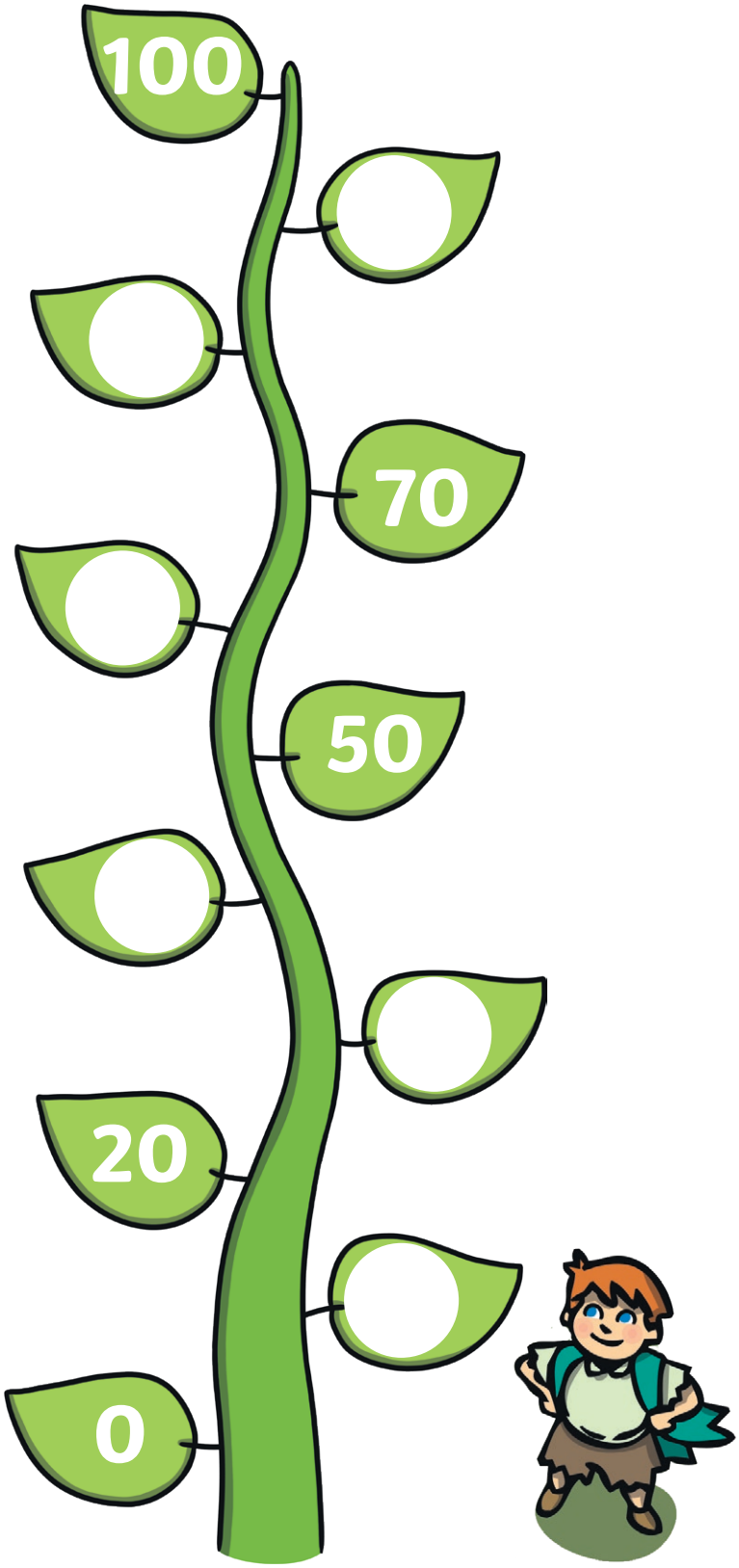

Help Jack climb the beanstalk by writing the missing multiples of 10 on the leaves. Remember to use all the leaves.

visit twinkl.com

Jack and the Beanstalk Missing Numbers - **Answers**

Page 1 – Counting in 2s

0, 2, 4, 6, 8, 10, 12, 14, 16, 18, 20

Page 2 – Counting in 5s

0, 5, 10, 15, 20, 25, 30, 35, 40, 45, 50

Page 3 – Counting in 10s

0, 10, 20, 30, 40, 50, 60, 70, 80, 90, 100

visit twinkl.com